EYFS

DAILY MATHS

1.05.20

COUNTING

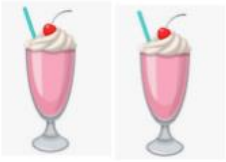	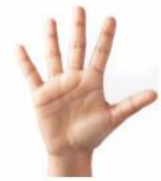	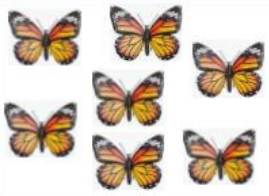	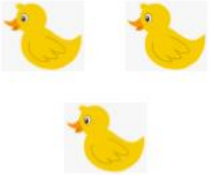	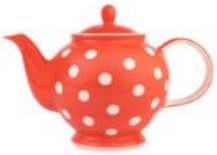
How many?	How many?	How many?	How many?	How many?
2	5	7	3	1

CALCULATING

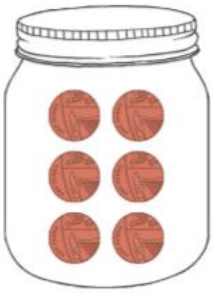

6p

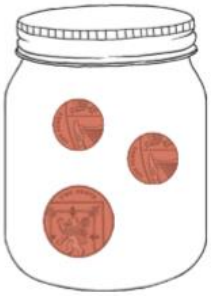

4p

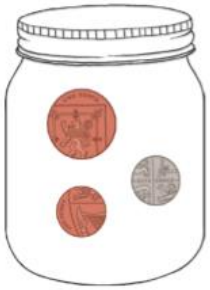

8p

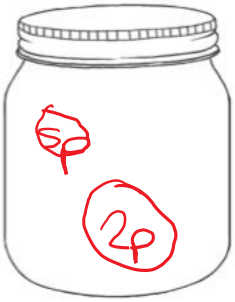

7p

9 - 6 = 3

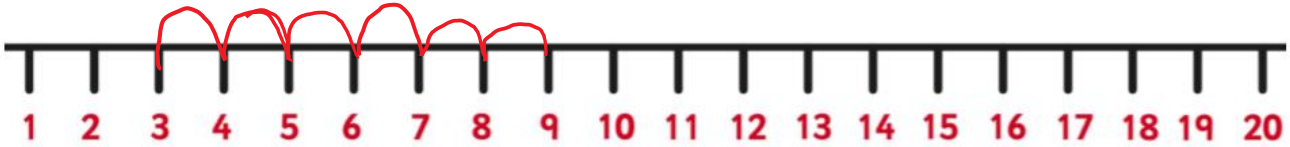

ODD ONE OUT

Find the odd one out and tell us why it is odd.

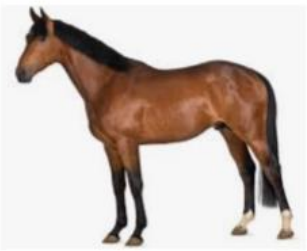

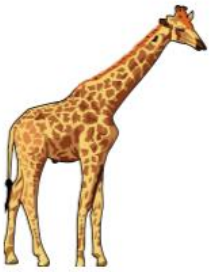

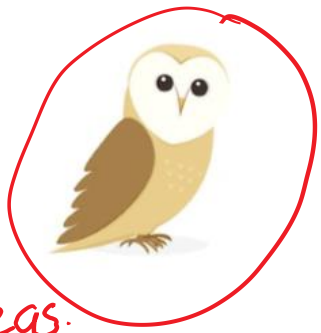

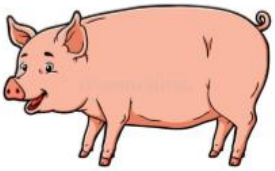

The others have 4 legs.