EYFS

DAILY MATHS

29.04.20

COUNTING

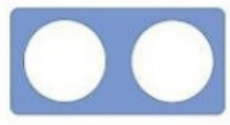	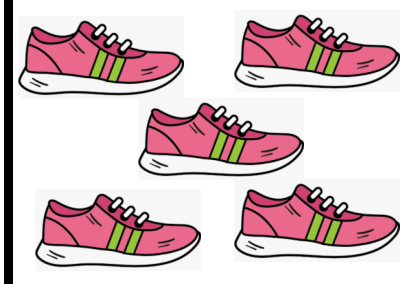	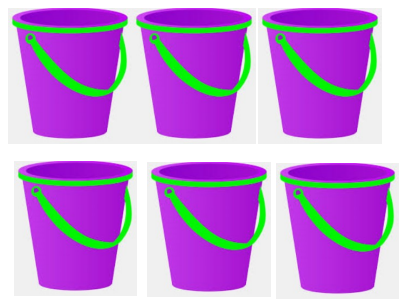	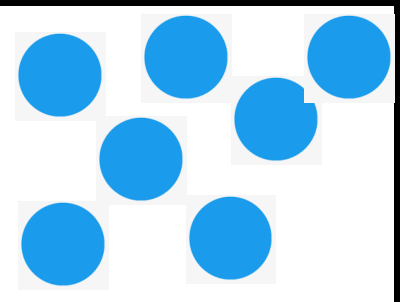	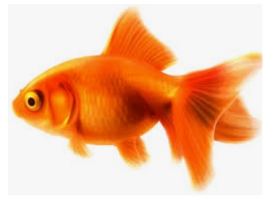
How many?	How many?	How many?	How many?	How many?

CALCULATING

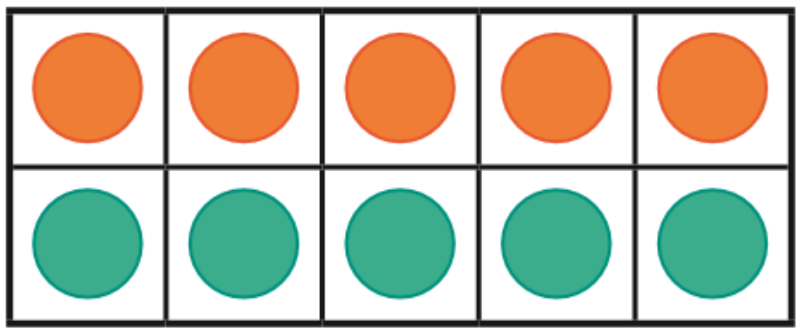

5 + ☐ = 10

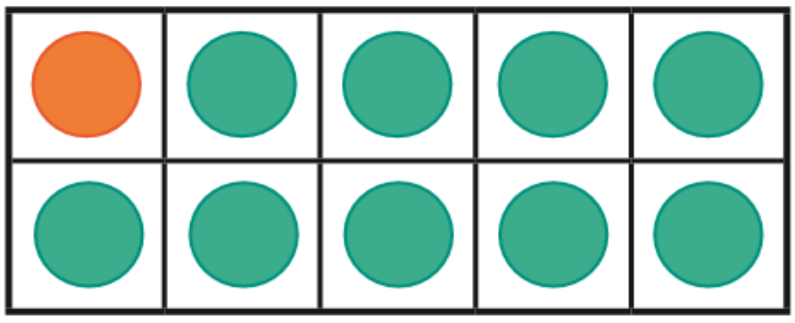

1 + ☐ = 10

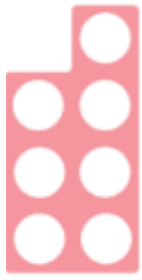

−

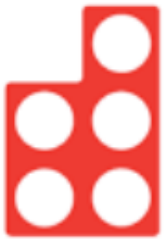

=

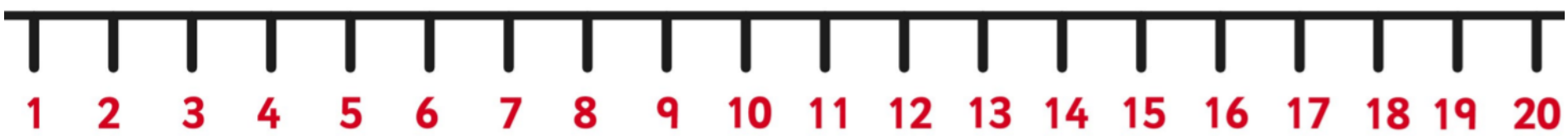

ODD ONE OUT

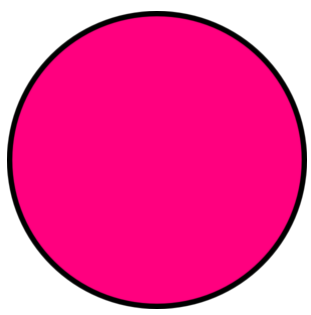

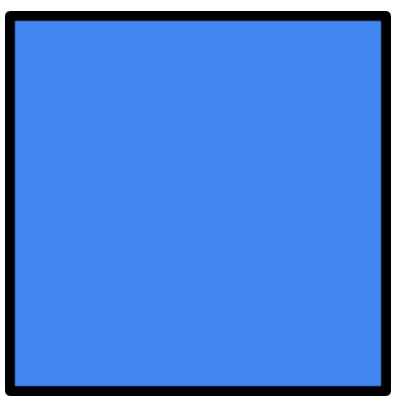

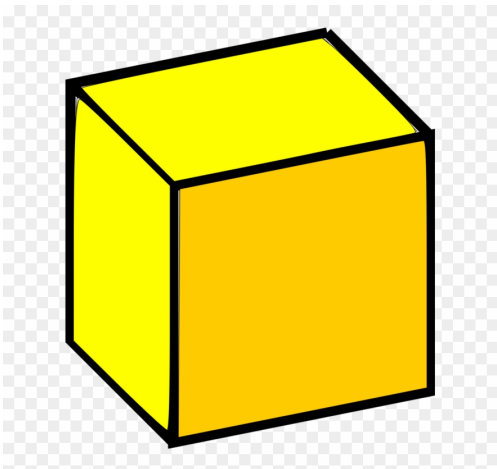

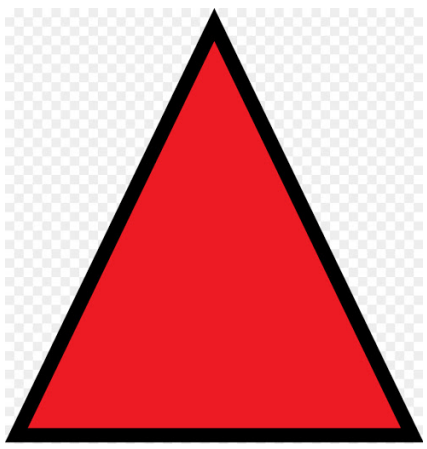

Find the odd one out and tell us why it is odd.