EYFS

DAILY MATHS

01.06.20

COUNTING

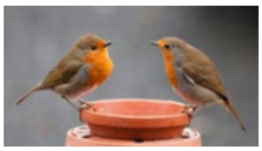	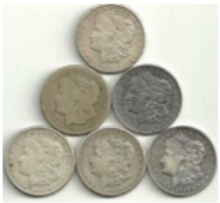	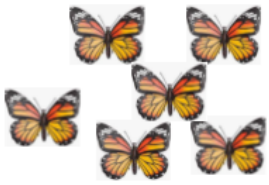	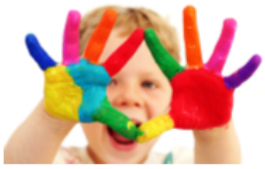	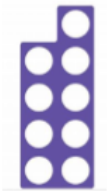
How many? 2	How many? 6	How many? 6	How many? 10	How many? 9

CALCULATING

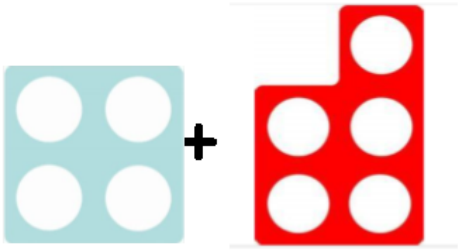 + = 9

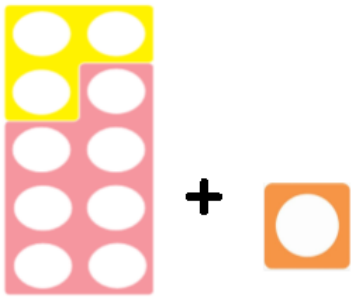 + = 11

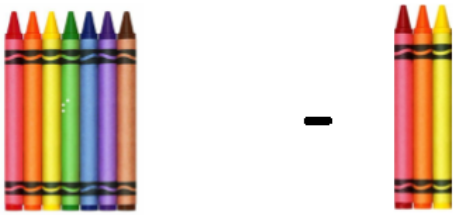 - = 4

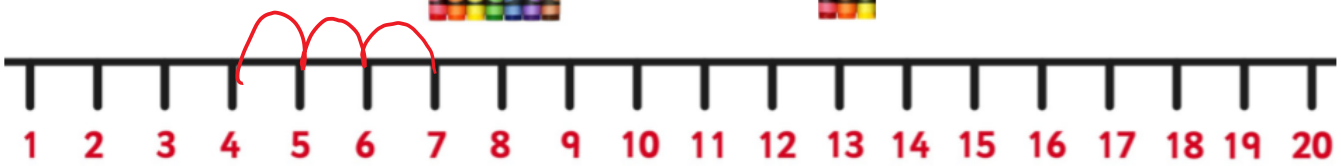

DOUBLES

Can you find the doubles?

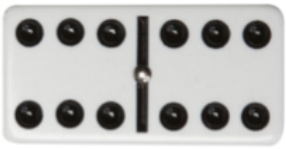

Double 6 is 12

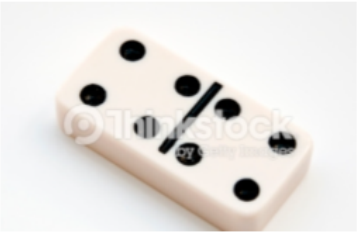

Double 4 is 8

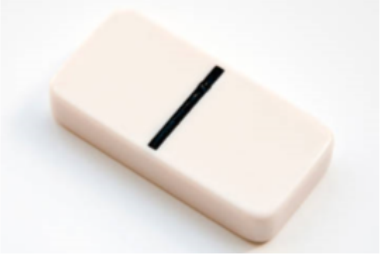

Double 0 is 0