EYFS

DAILY MATHS

01.06.20

COUNTING

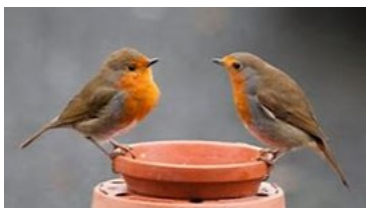	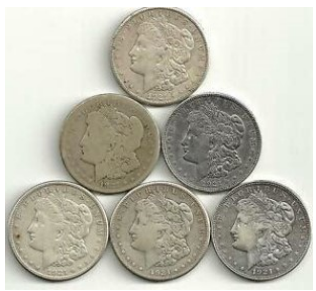	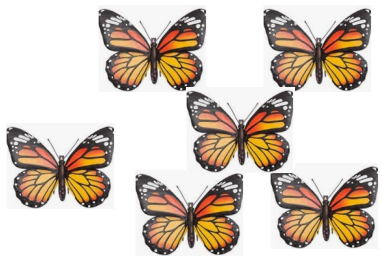	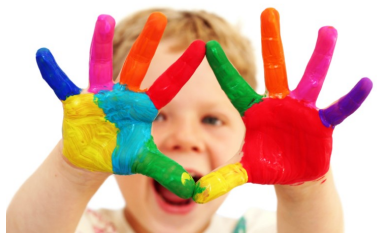	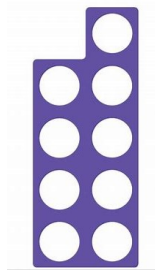
How many?	How many?	How many?	How many?	How many?

CALCULATING

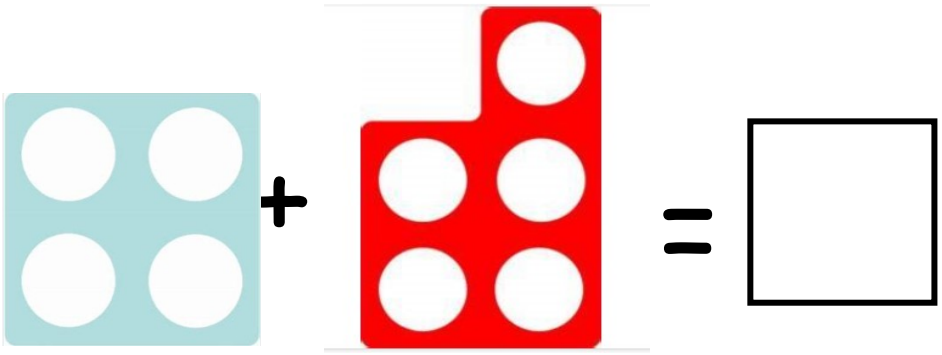

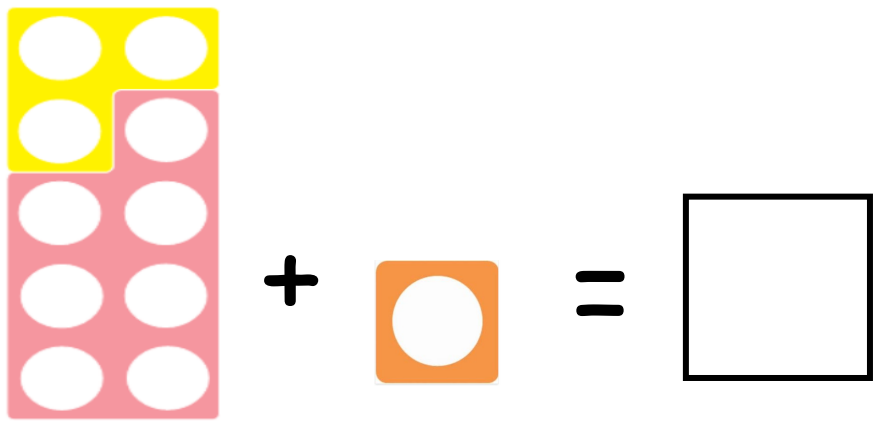

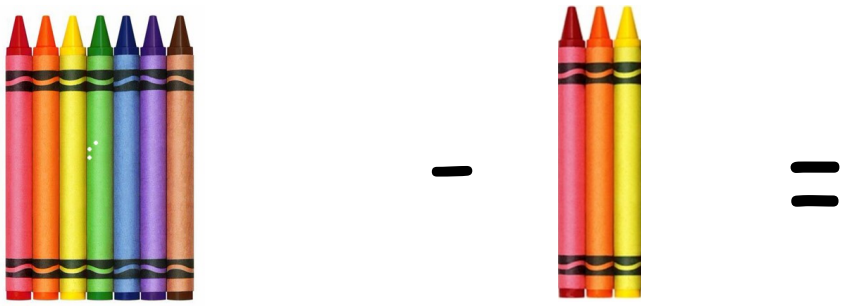

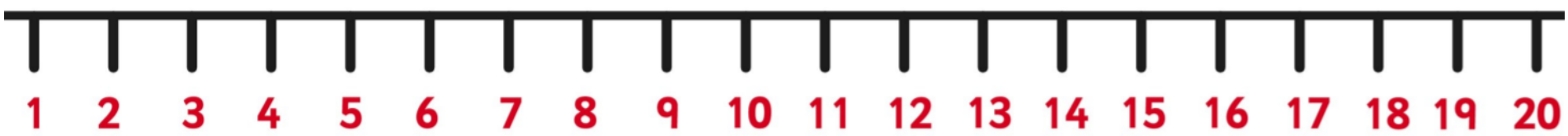

DOUBLES

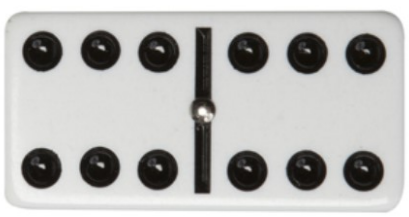

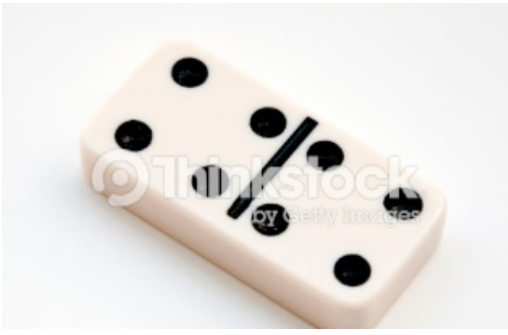

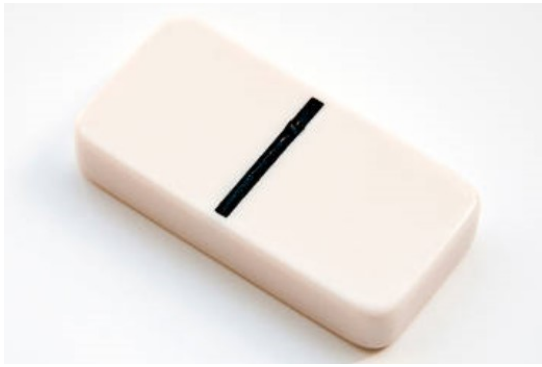

Can you find the doubles?

Double 6 is

Double 4 is

Double 0 is