EYFS

DAILY MATHS

02.06.20

COUNTING

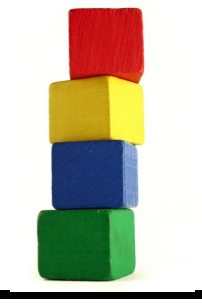	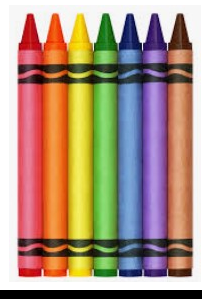	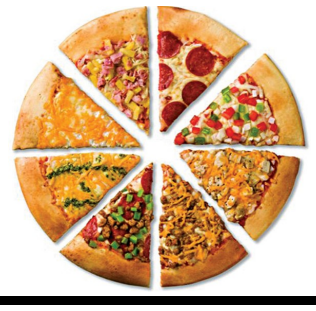	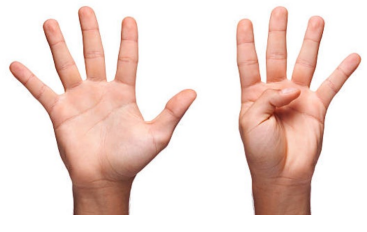	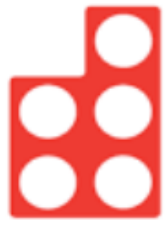
How many?	How many?	How many?	How many?	How many?

CALCULATING

4 + 6 =

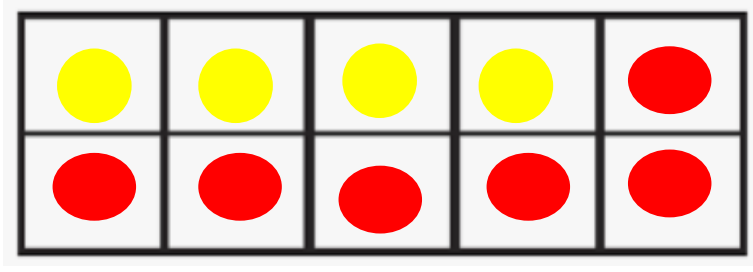

5 + 2 =

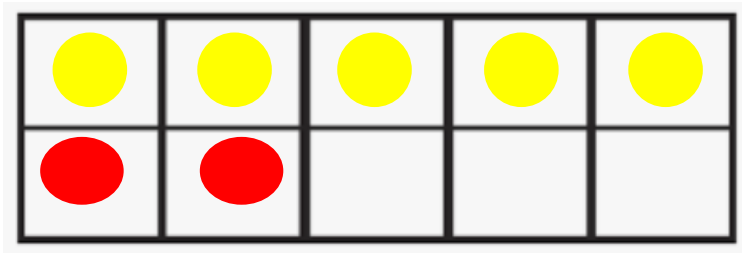

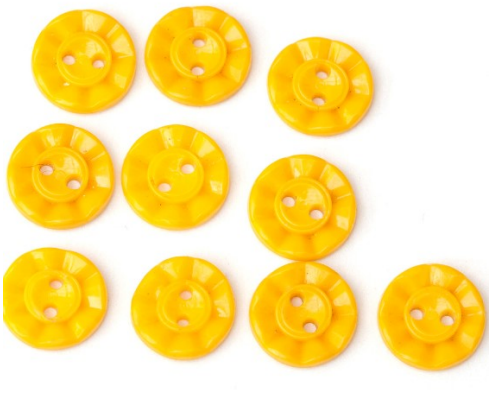

\- 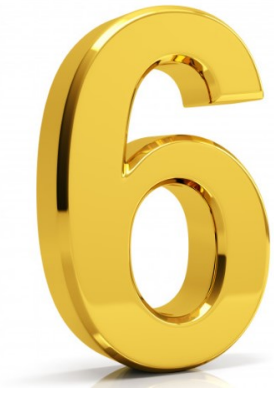 =

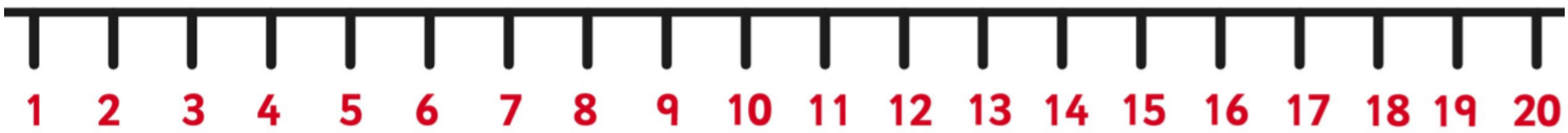

ONE MORE THAN

Can you find one more than these numbers?

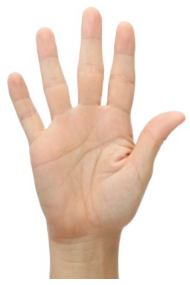

One more than 5 is

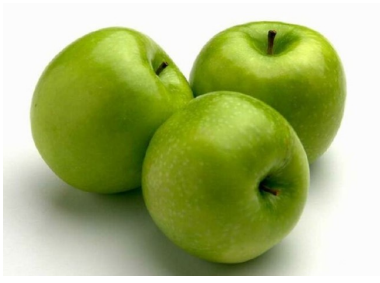

One more than 3 is

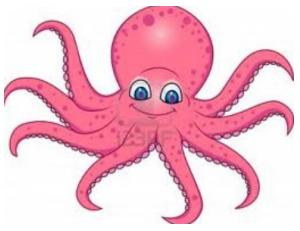

One more than 8 is

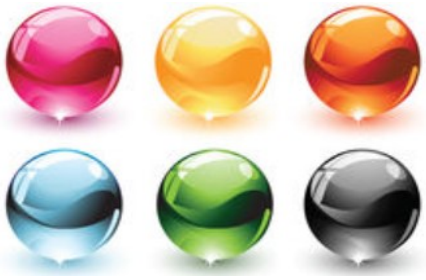

One more than 6 is