EYFS

DAILY MATHS

04.06.20

COUNTING

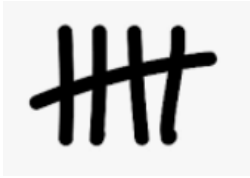	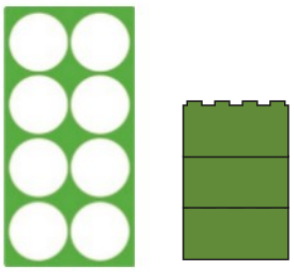	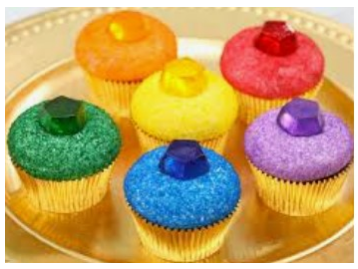	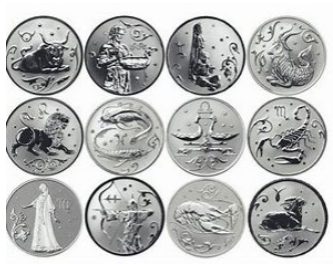	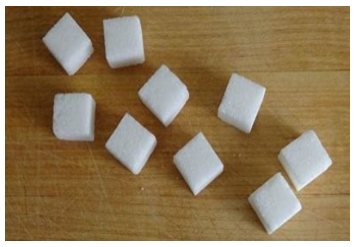
How many?	How many?	How many?	How many?	How many?

CALCULATING

First, 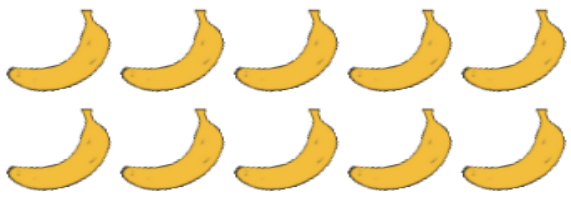 there are 10 bananas.	Then, 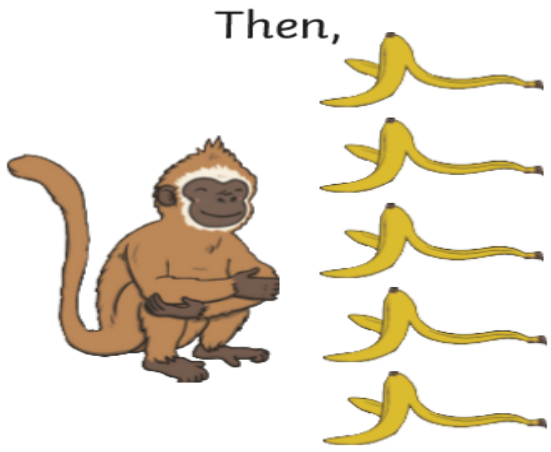 Hungry Monkey eats 5.	Now, how many are left?
First, 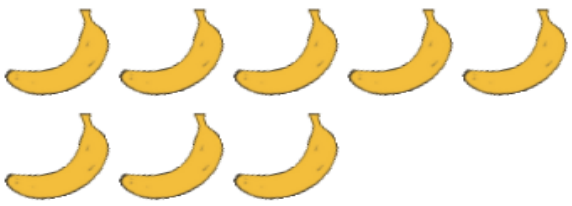 there are 8 bananas.	Then, 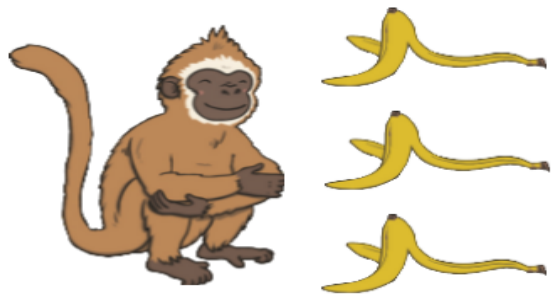 Hungry Monkey eats 3.	Now, how many are left?

MEASURE

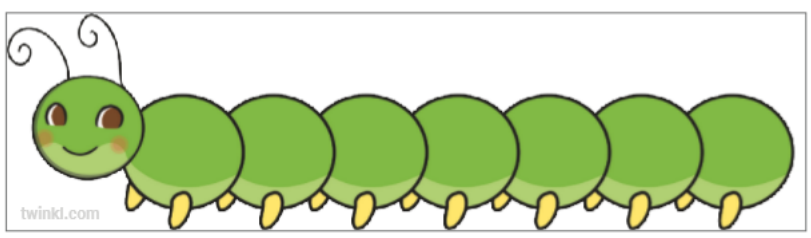

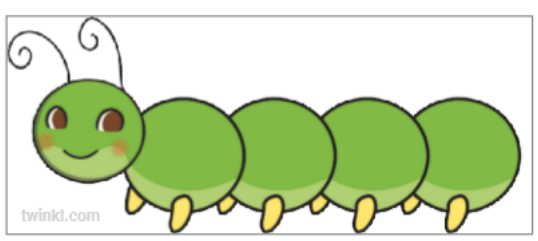

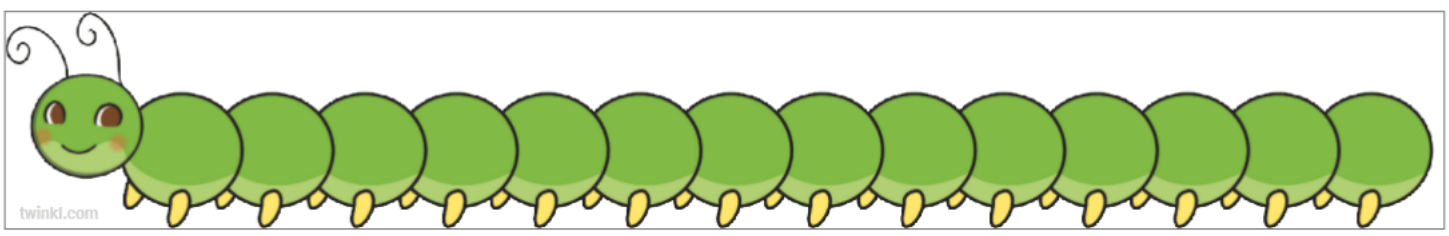

Which caterpillar is the shortest?

Which caterpillar is the longest?

How do you know this?