EYFS

DAILY MATHS

05.06.20

COUNTING

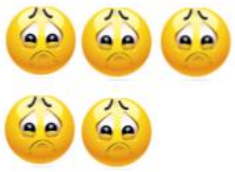	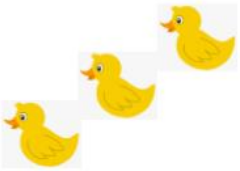	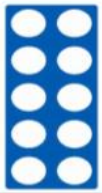	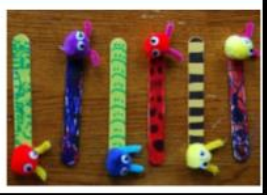	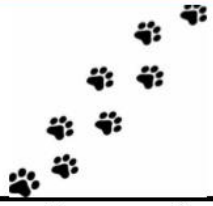
How many?	How many?	How many?	How many?	How many?
5	3	10	6	8

CALCULATING

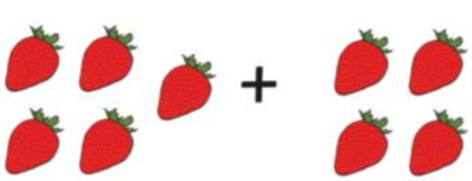 + = 9

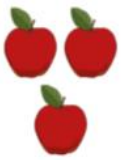 + 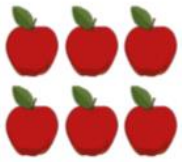 = 9

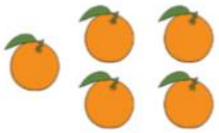 + 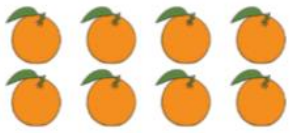 = 13

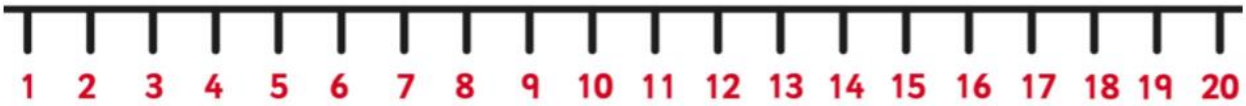

PATTERN

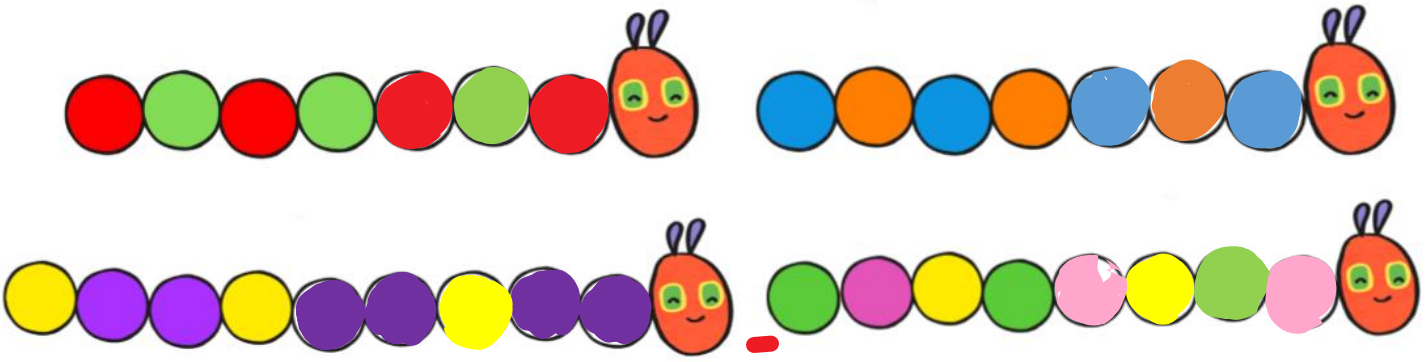

Continue the patterns below.