EYFS

DAILY MATHS

07/05/2020

COUNTING

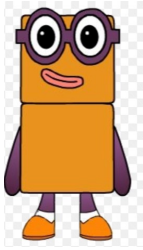	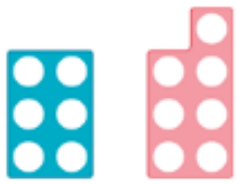	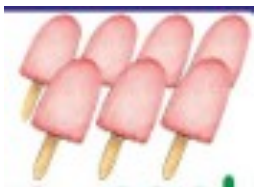	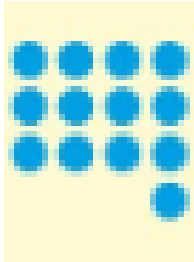	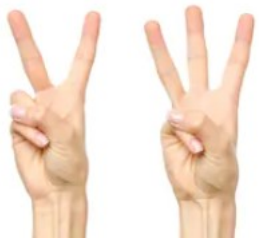
How many?	How many?	How many?	How many?	How many?

CALCULATING

6 + 3 =

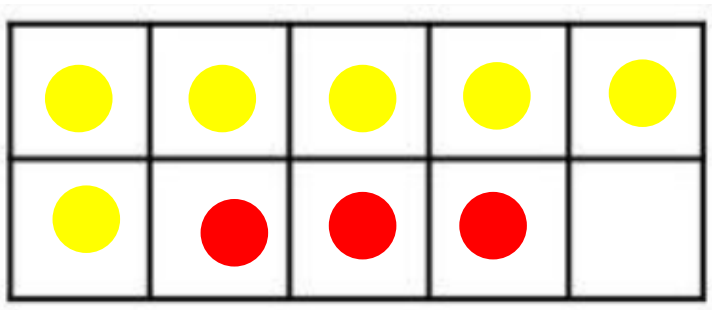

4 + 2 =

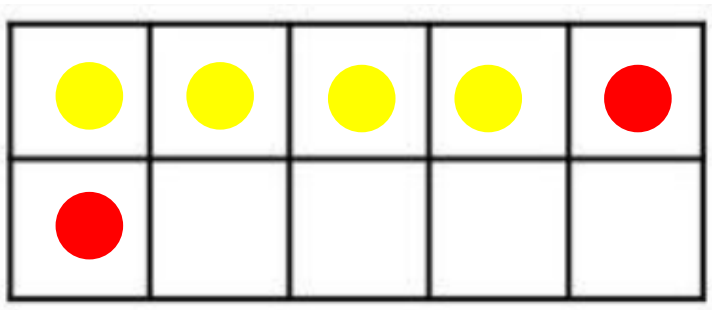

7 - 1 =

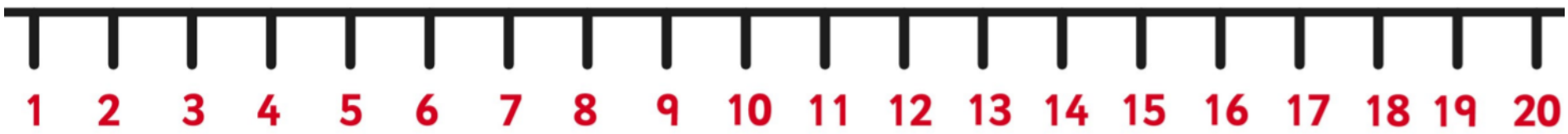

ONE MORE THAN

Can you find one more than these numbers?

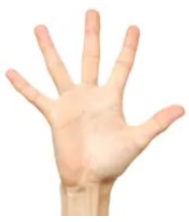

One more than 5 is ☐

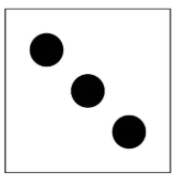

One more than 3 is ☐

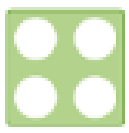

One more than 4 is ☐

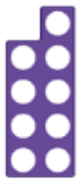

One more than 9 is ☐