EYFS

DAILY MATHS

13.05.20

## COUNTING

| | | | | |
|---|---|---|---|---|
| 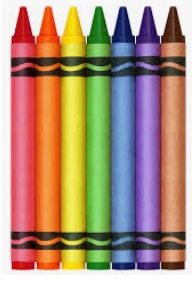 | 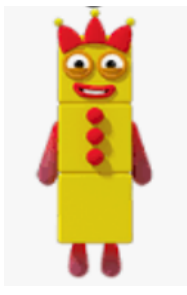 | 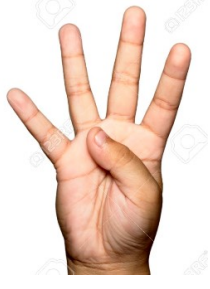 | 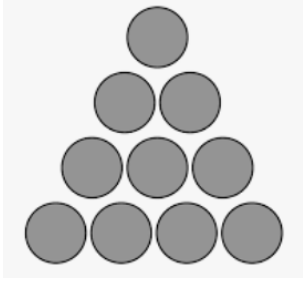 | 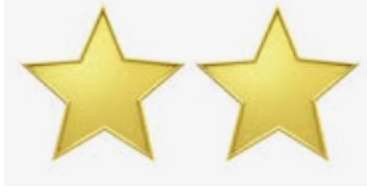 |
| How many? | How many? | How many? | How many? | How many? |

## CALCULATING

*4 + 3 =*

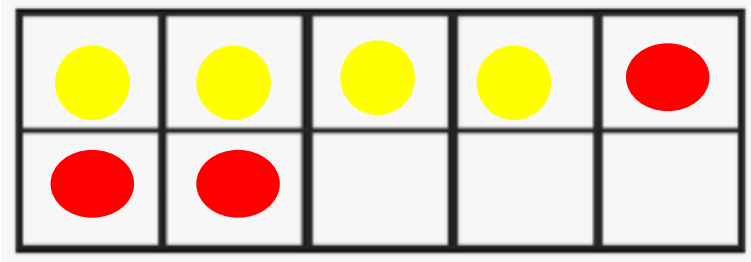

*7 + 2 =*

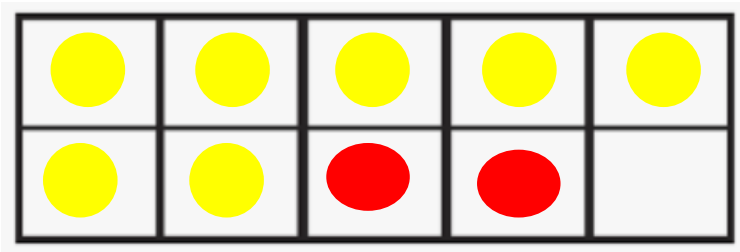

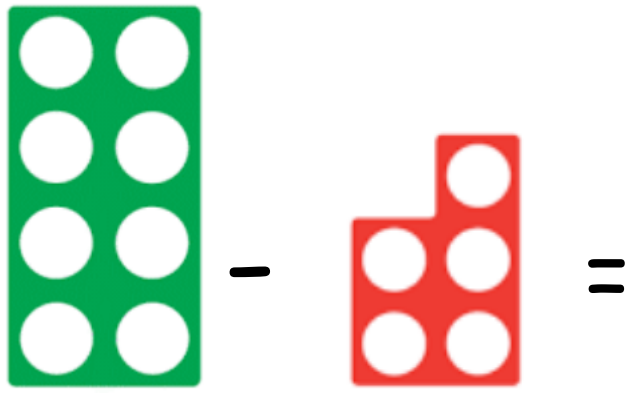

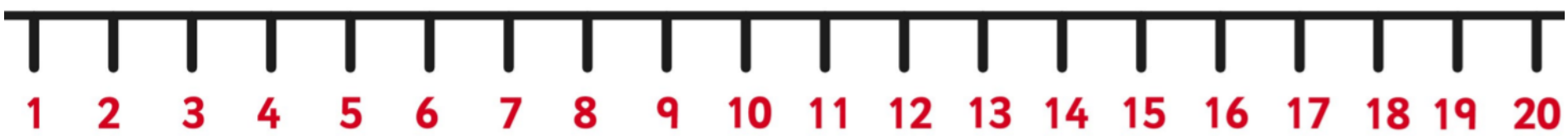


## ONE MORE THAN

Can you find one more than these numbers?

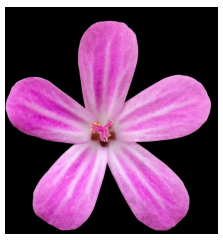

One more than 5 is

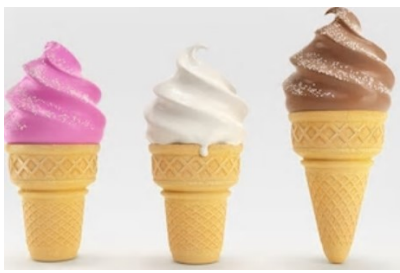

One more than 3 is

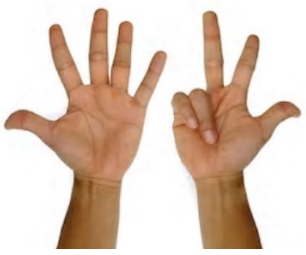

One more than 8 is

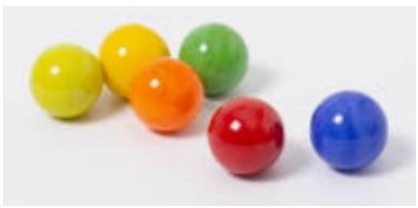

One more than 6 is