EYFS

DAILY MATHS

14.05.20

COUNTING

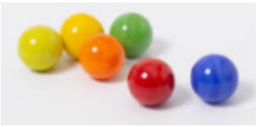	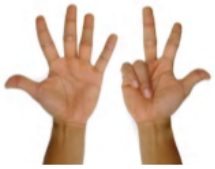	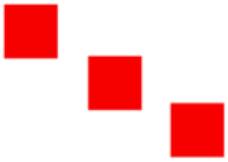	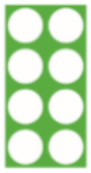	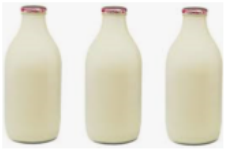
How many?	How many?	How many?	How many?	How many?
6	8	3	8	3

CALCULATING

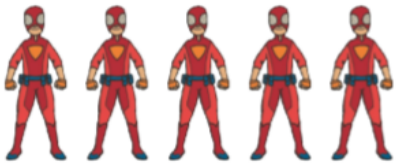 + 5 = 10

6 + 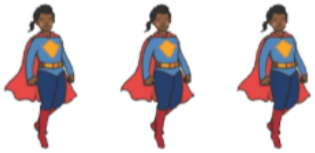 = 9

10 - 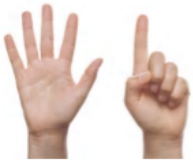 = 4

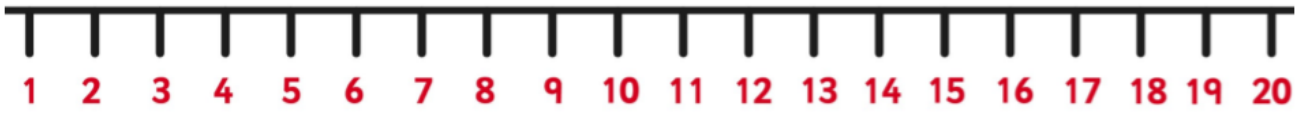

ODD ONE OUT

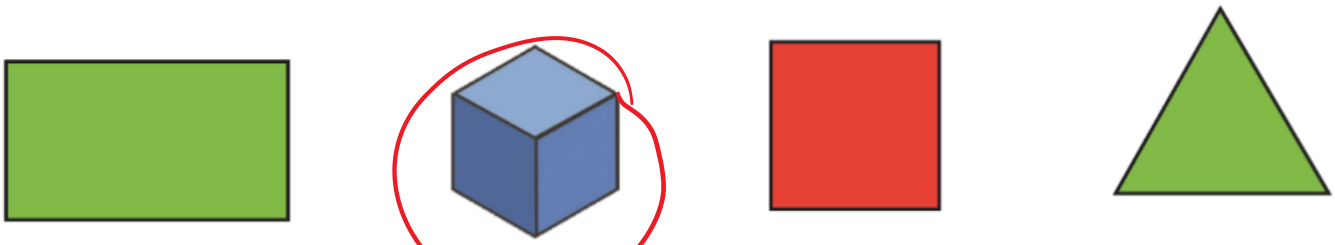

Find the odd one out and explain why.

It is a 3D shape