EYFS

DAILY MATHS

14.05.20

COUNTING

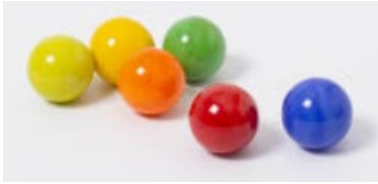	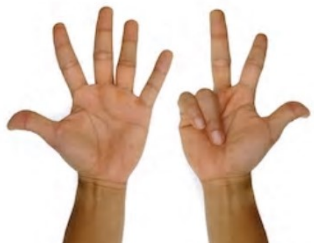	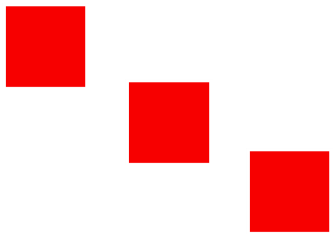	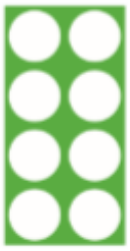	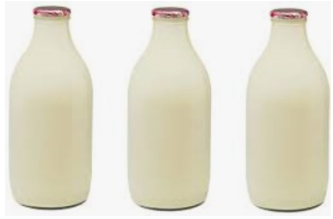
How many?	How many?	How many?	How many?	How many?

CALCULATING

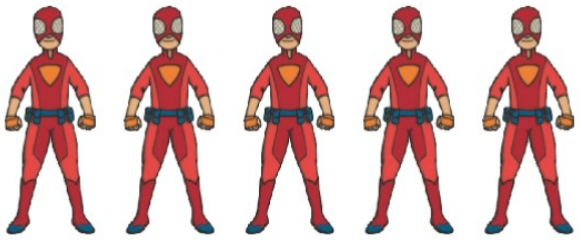 + 5 = ☐

6 + 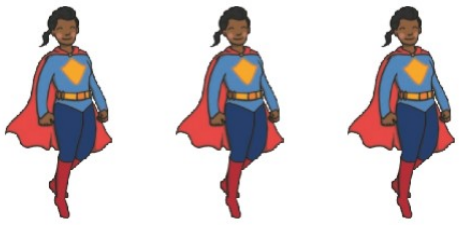 = ☐

10 - 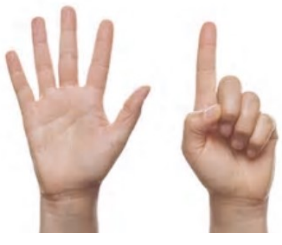 = ☐

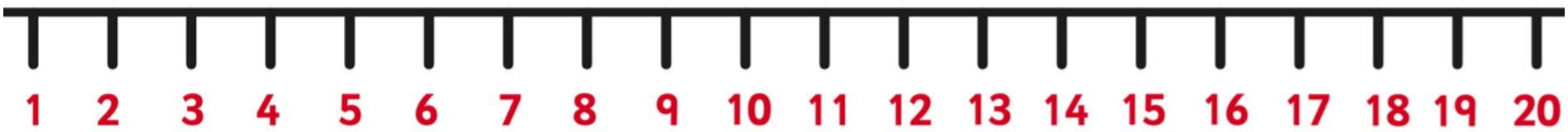

ODD ONE OUT

Find the odd one out and explain why.

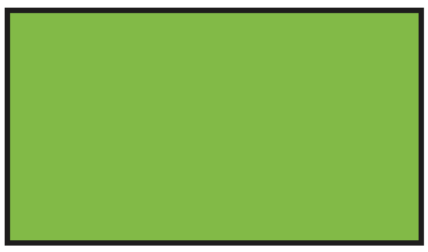

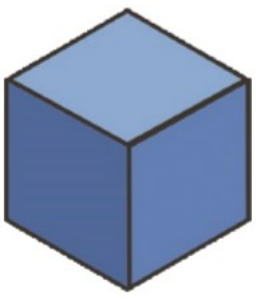

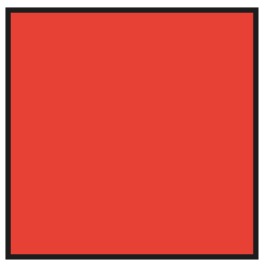

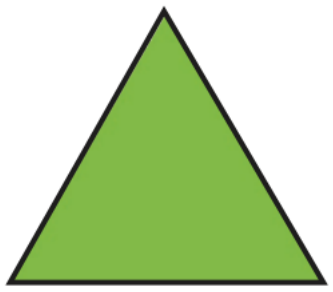