EYFS

DAILY MATHS

15.05.20

COUNTING

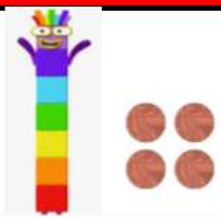	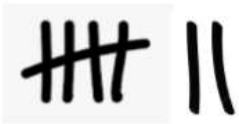	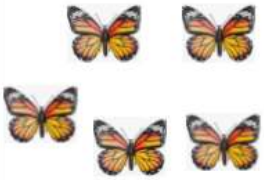	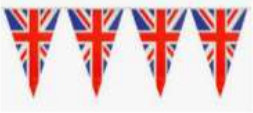	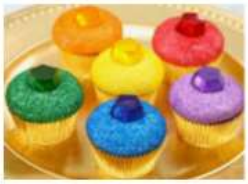
How many?	How many?	How many?	How many?	How many?
11	7	5	4	6

CALCULATING

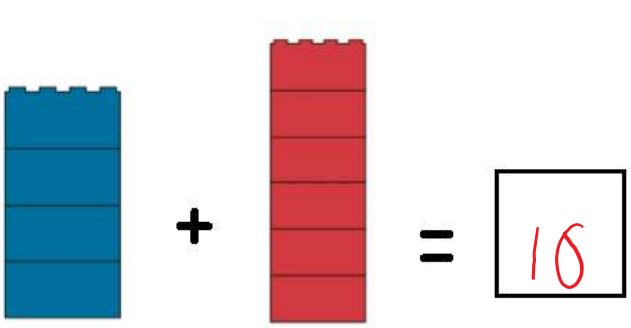

= 10

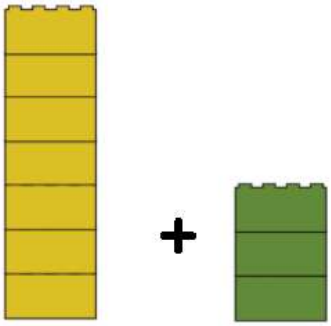

= 10

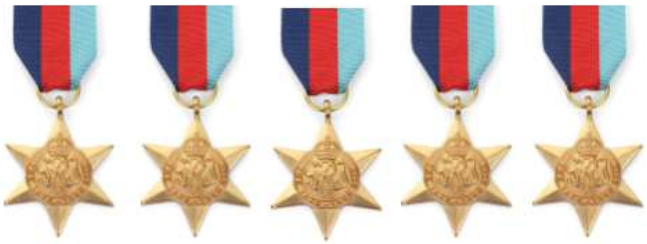

- 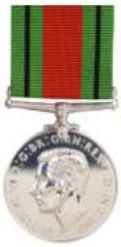

= 4

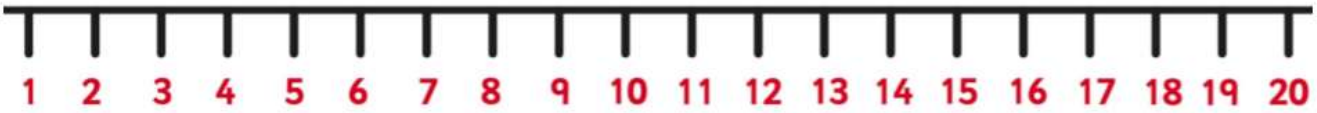

DOUBLES

Can you find the doubles?

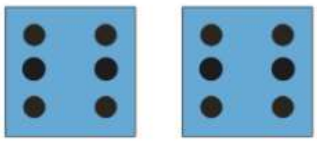

Double 6 is 12

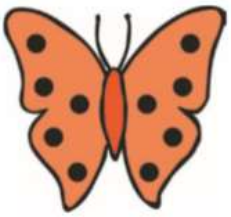

Double 5 is 10

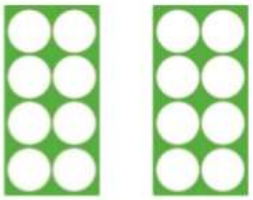

Double 8 is 16