EYFS

DAILY MATHS

15.05.20

## COUNTING

| | | | | |
|---|---|---|---|---|
| 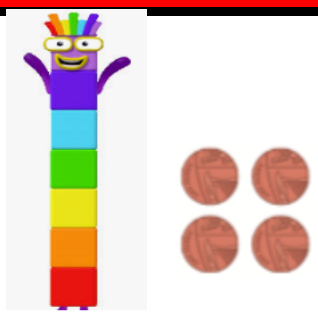 | 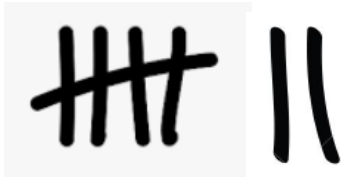 | 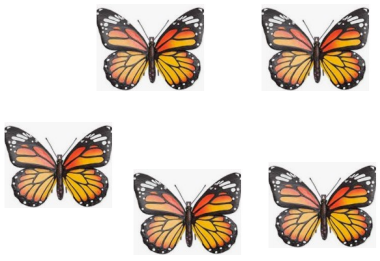 | 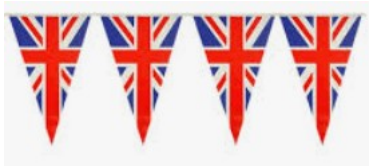 | 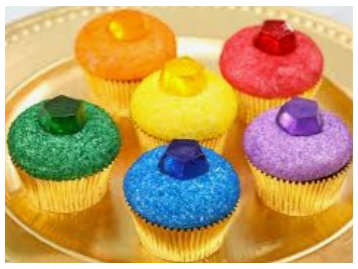 |
| How many? | How many? | How many? | How many? | How many? |

## CALCULATING

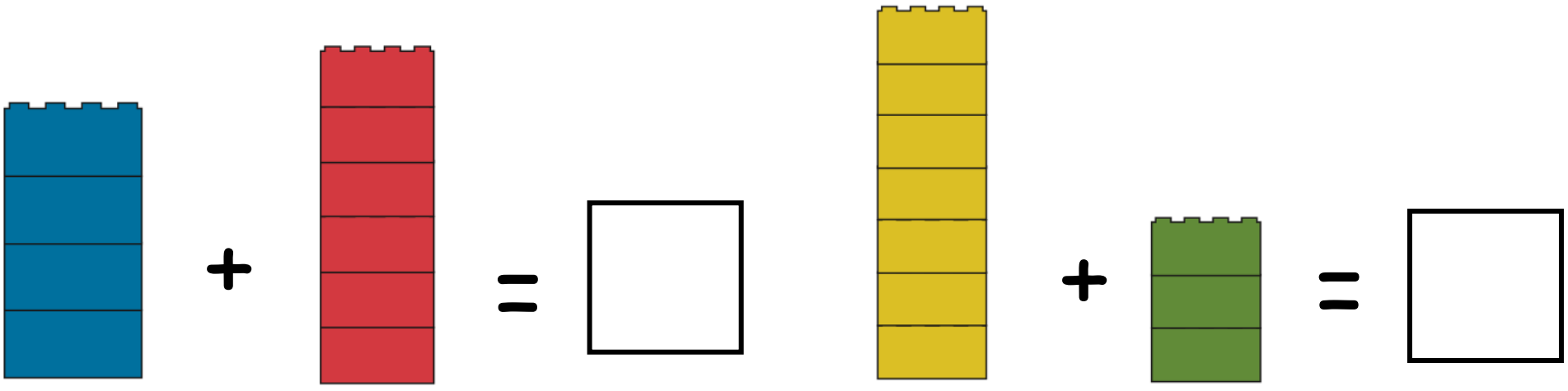

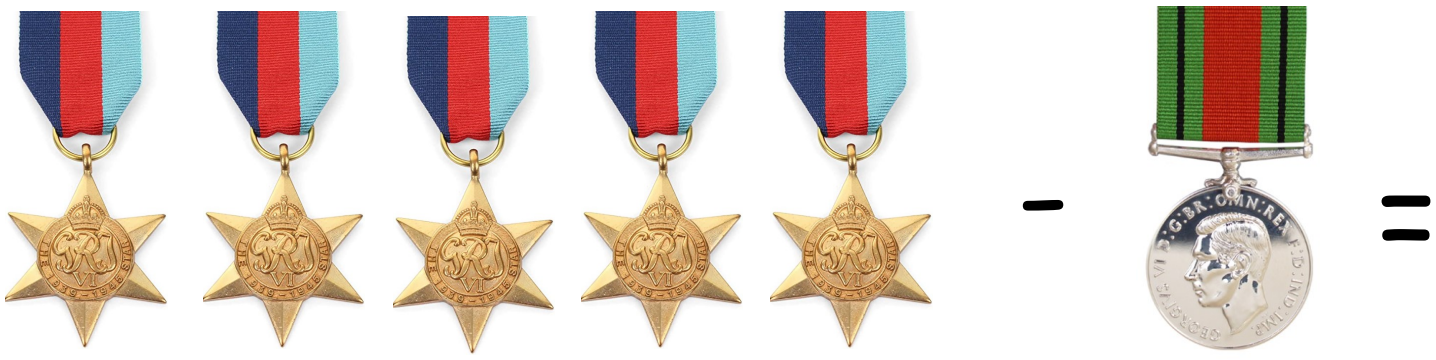

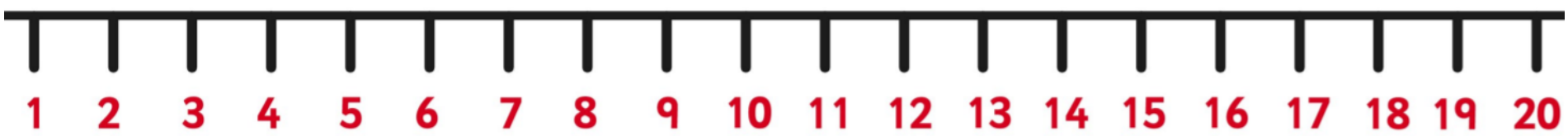


## DOUBLES

Can you find the doubles?

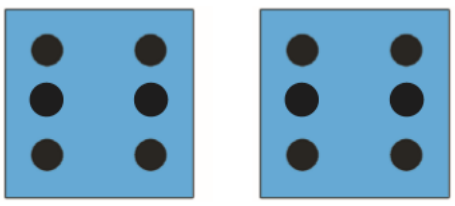

Double 6 is

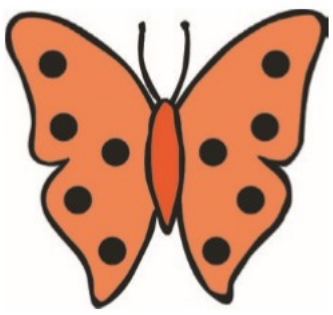

Double 5 is

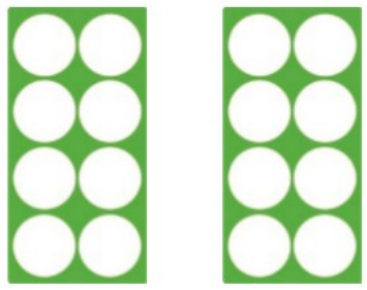

Double 8 is