EYFS

DAILY MATHS

18/05/2020

## COUNTING

| | | | | |
|---|---|---|---|---|
| 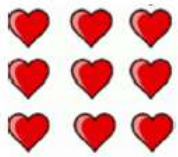 | 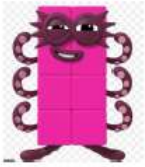 | 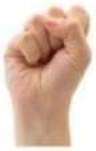 | 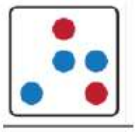 | 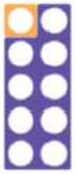 |
| How many? 9 | How many? 8 | How many? 0 | How many? 5 | How many? 10 |

## CALCULATING

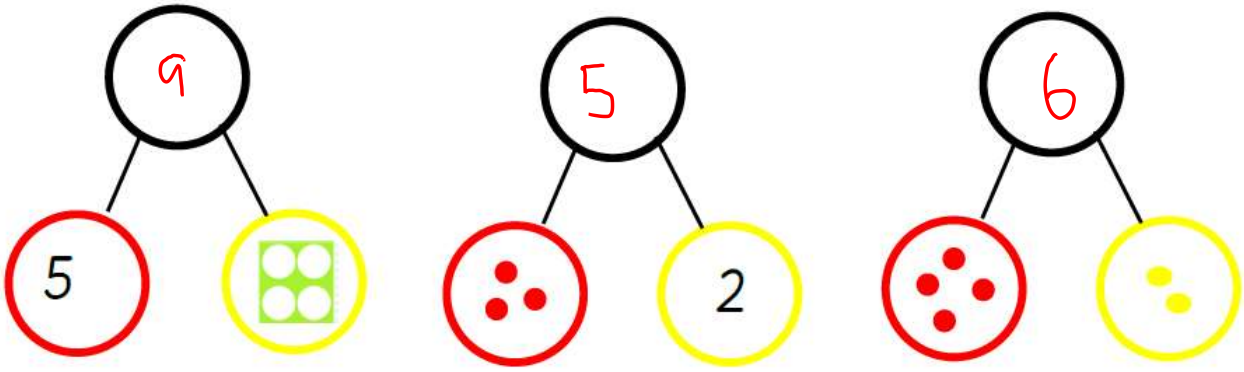


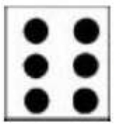 - 3 = 3

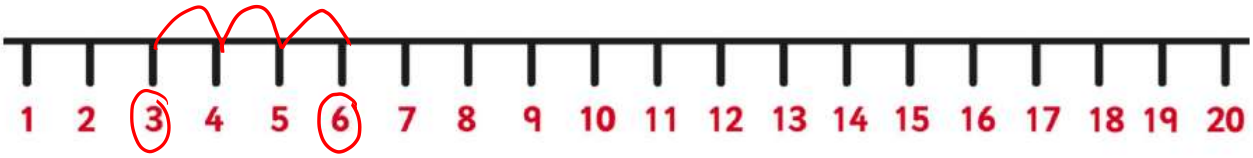


## Measurement

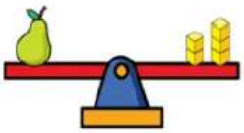

How much does the pear weigh?

5 cubes

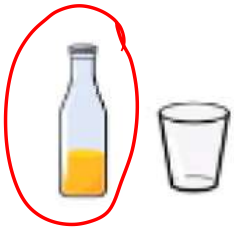

Which item is taller, the bottle or glass?

Bottle

Can you find an object longer than your pencil?

Can you find an object shorter than your pencil?