EYFS

DAILY MATHS

19/05/2020

COUNTING

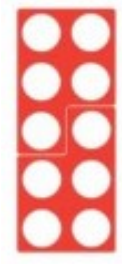	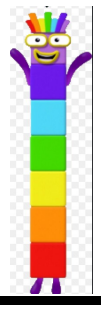	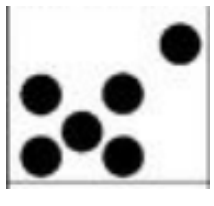	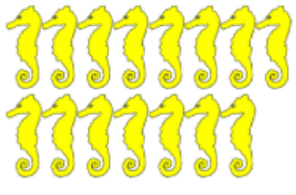	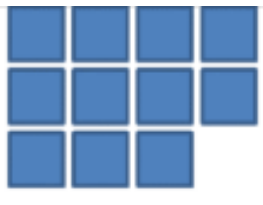
How many?	How many?	How many?	How many?	How many?

CALCULATING

Use the number line to find the answer.

10 - 6 = ☐

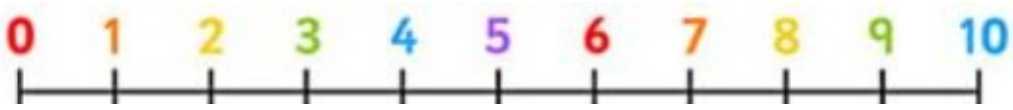

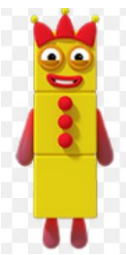 + 4 = ☐

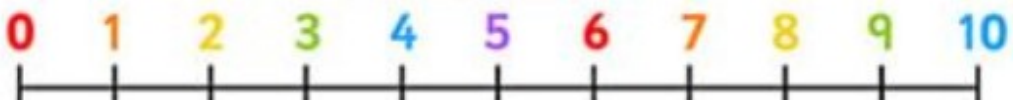

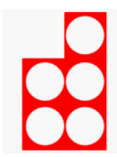 - 3 = ☐

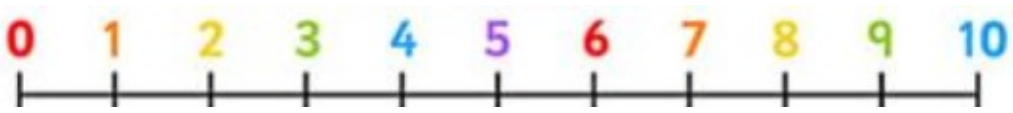

4 + 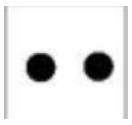 = ☐

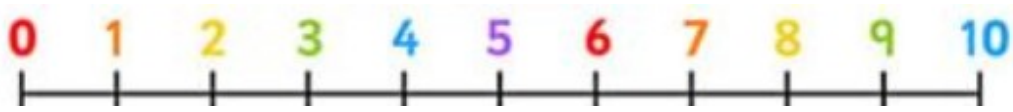

Doubles

Can you find the doubles?

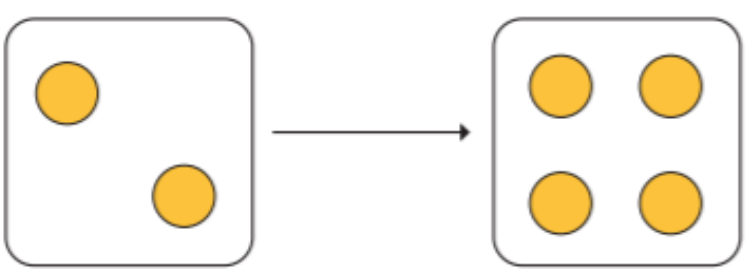

Double 2 is ☐

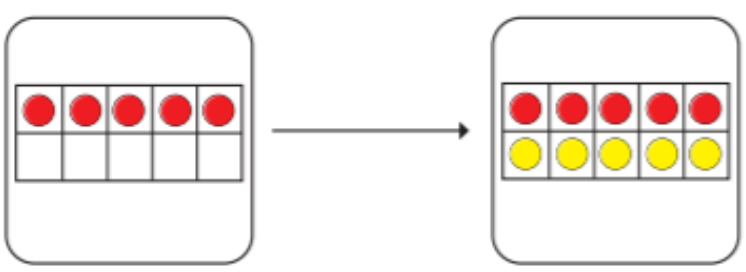

Double ☐ is ☐