EYFS

DAILY MATHS

20/05/2020

COUNTING

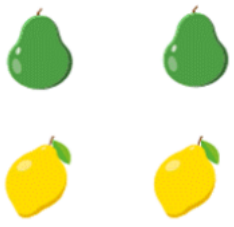	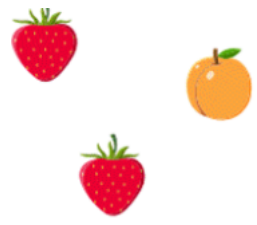	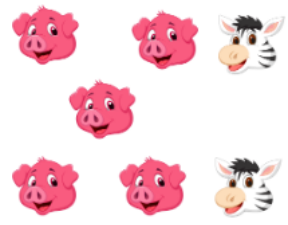	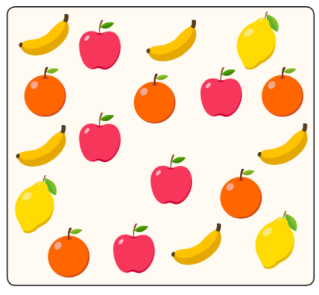	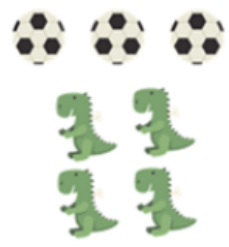
How many lemons?	How many oranges?	How many pigs?	How many bananas?	How many footballs?

CALCULATING

Use the tens frame to help you find the answers.

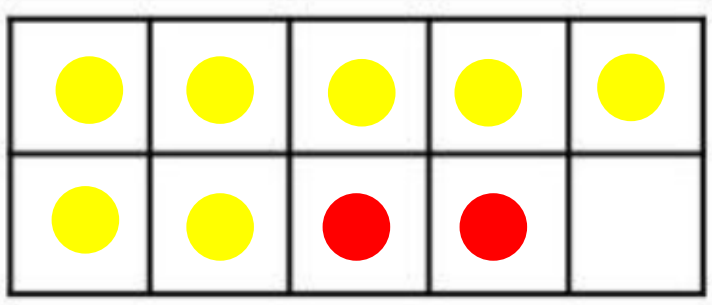

7 + 2 = ☐

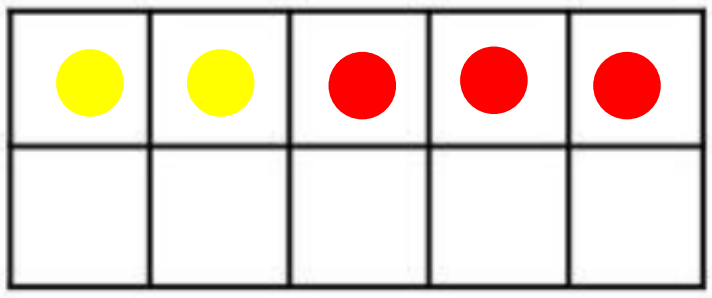

2 + ☐ = 5

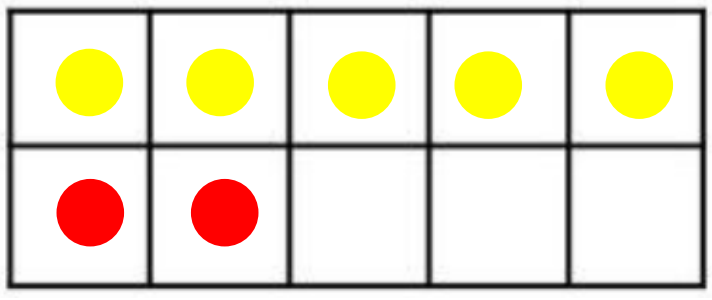

5 + 2 = ☐

Halves

Can you find the half?

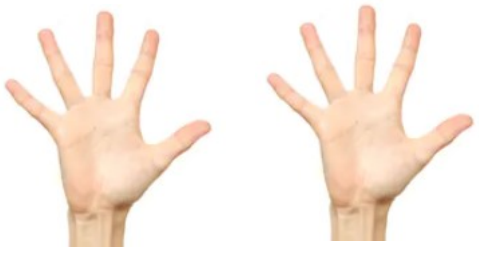

Half of 10 is ☐

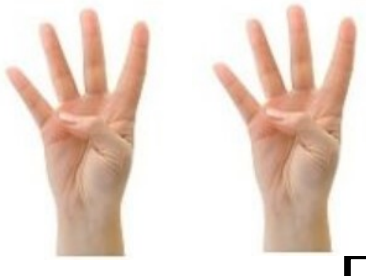

Half of 8 is ☐

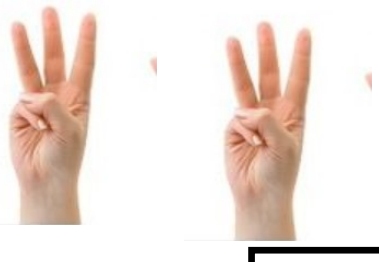

Half of 6 is ☐