EYFS

DAILY MATHS

21/05/2020

COUNTING

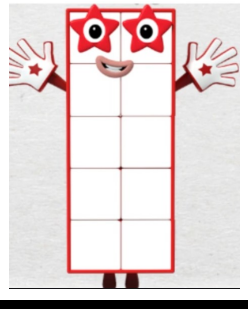	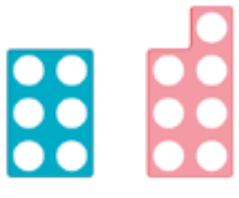	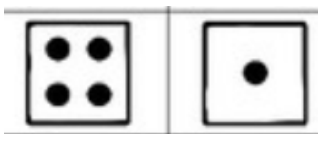	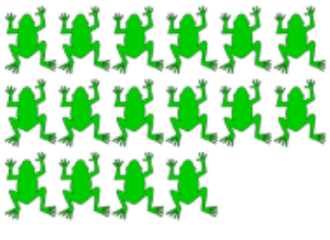	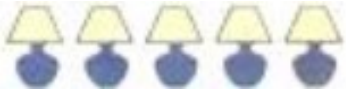
How many?	How many?	How many?	How many?	How many?

CALCULATING

Use the tens frames to help you find number bonds to 10. Can you think of another way of making 10 in the empty tens

_____ + _____ =10

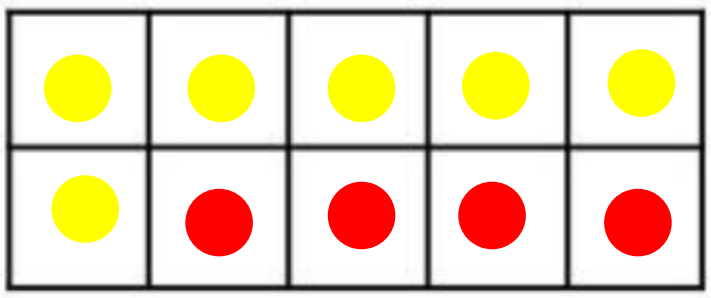

_____ + _____ =10

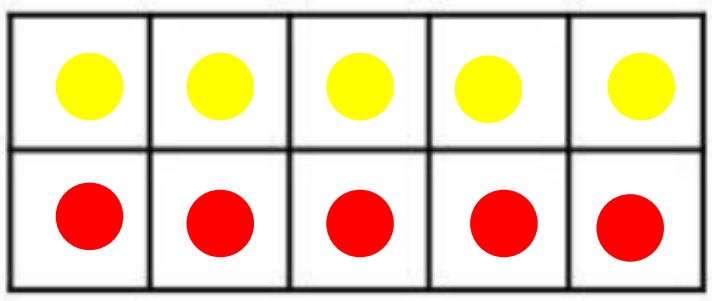

_____ + _____ =10

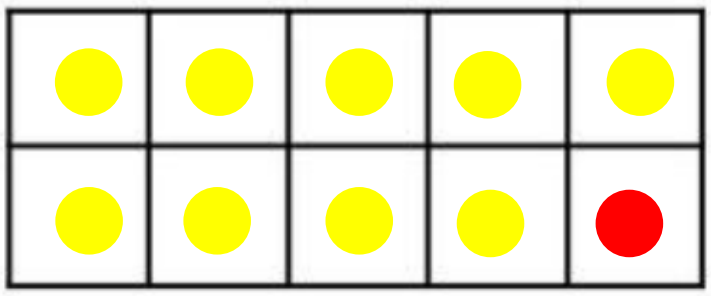

_____ + _____ =10

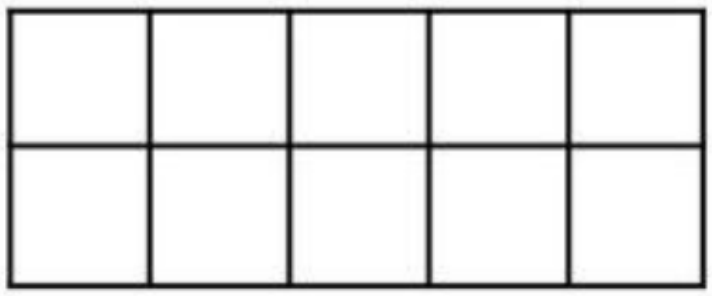

One less than...

Can you find one less than these numbers?

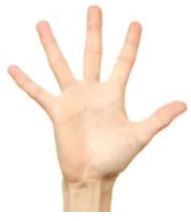

One less than 5 is ☐

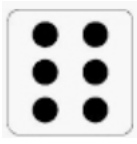

One less than 6 is ☐

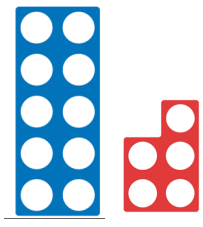

One less than 15 is ☐

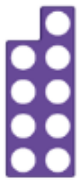

One less than 9 is ☐