EYFS

DAILY MATHS

04/05/2020

COUNTING

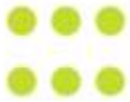	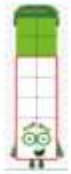	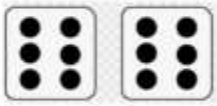	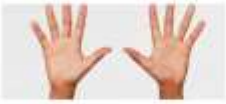	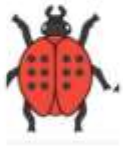
How many? 6	How many? 14	How many? 12	How many? 10	How many? 13

CALCULATING

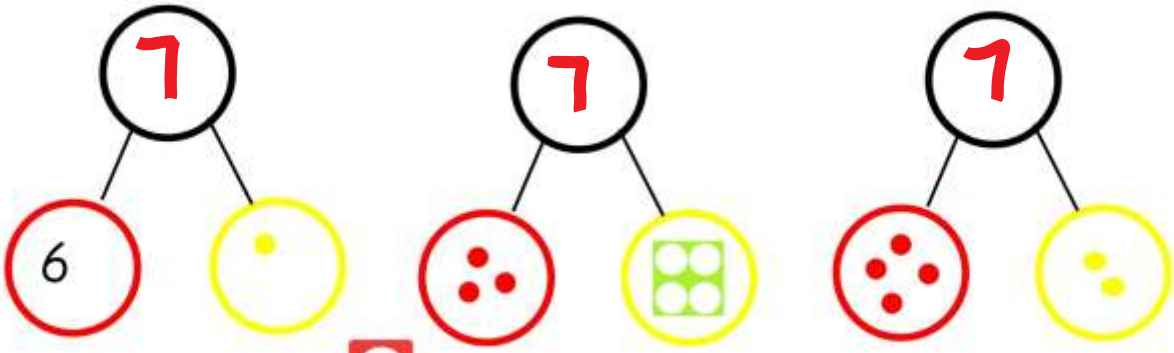

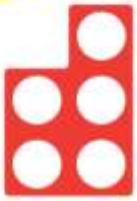

- 2 = 3

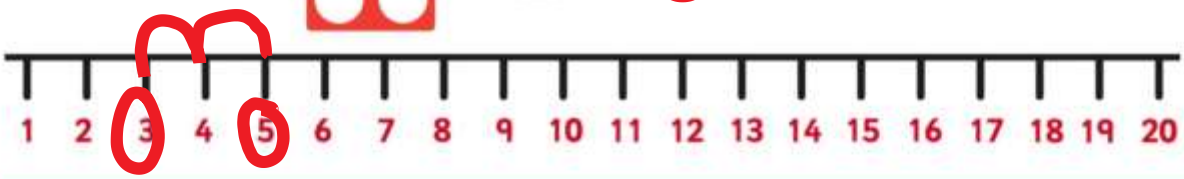

MISSING NUMBERS

Can you fill in the missing numbers?

5 6 7 8 9

12 13 14 15 16

10 11 12 13 14