EYFS

DAILY MATHS

08/05/2020

COUNTING

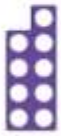	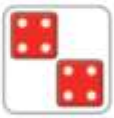	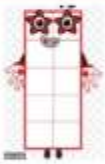	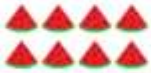	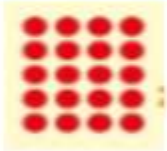
How many? 9	How many? 8	How many? 10	How many? 8	How many? 20

CALCULATING

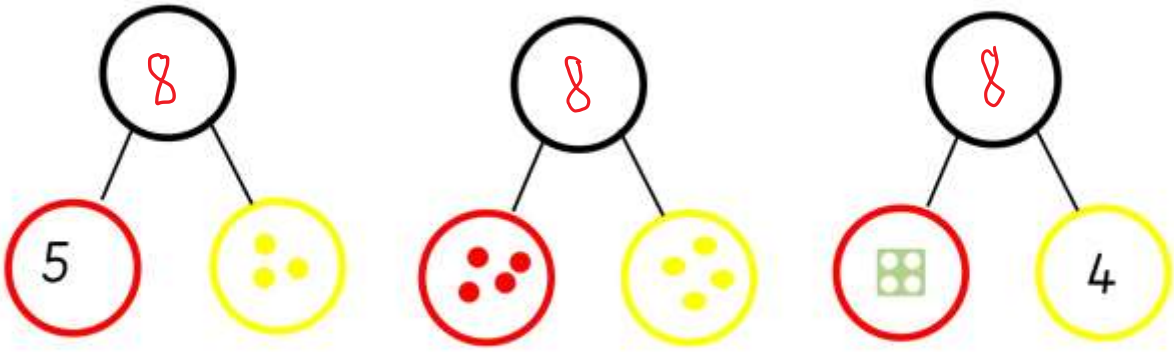

10 - 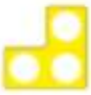 = 7

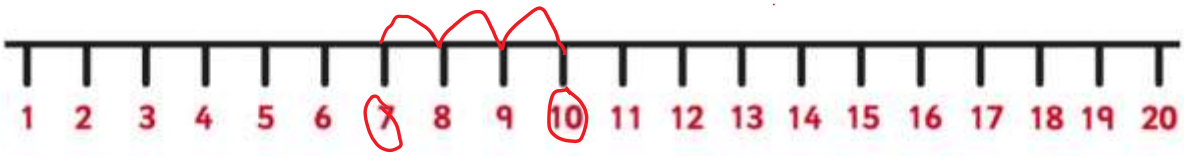

ODD ONE OUT

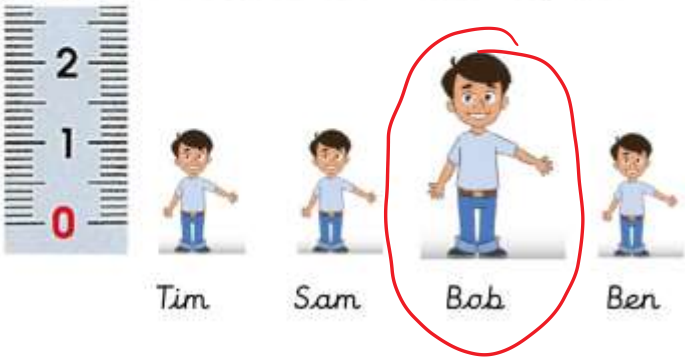

Can you find the odd one odd and explain why?

Bob is taller than the others.