EYFS

DAILY MATHS

02.07.20

COUNTING

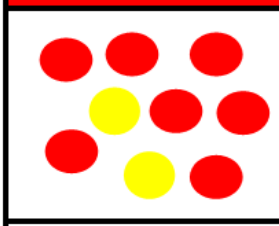	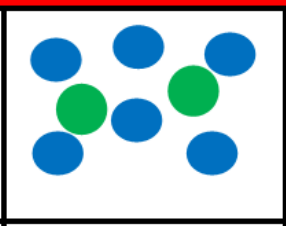	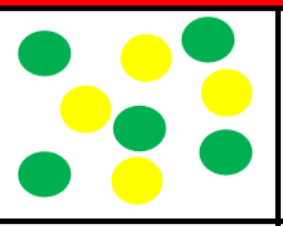	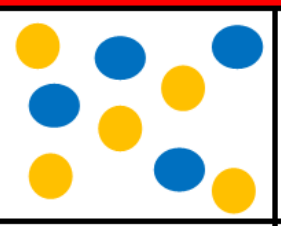	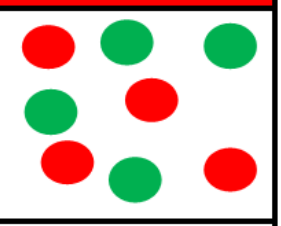
How many red?	How many blue?	How many green?	How many orange?	How many green?
7	6	5	5	4

CALCULATING - SUBTRACTION

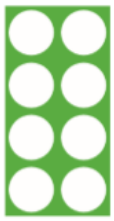 - 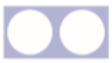 = 6

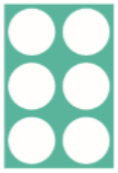 - = 3

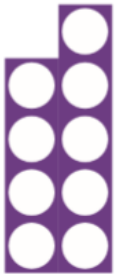 - 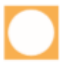 = 8

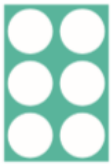 - = 2

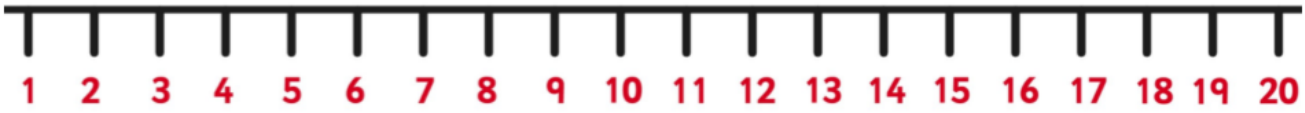

PROPERTIES OF 2D SHAPES

How many sides do each of these 2D shapes have?

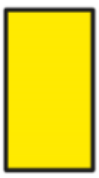

4

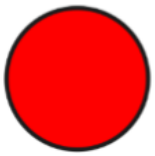

1

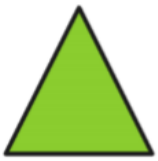

3

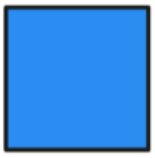

4

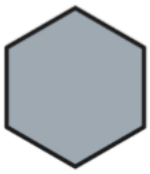

6