EYFS

DAILY MATHS

02.07.20

COUNTING

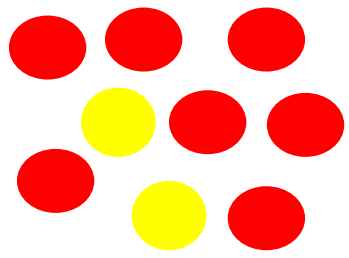	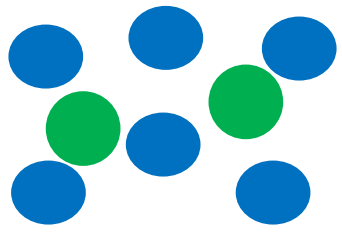	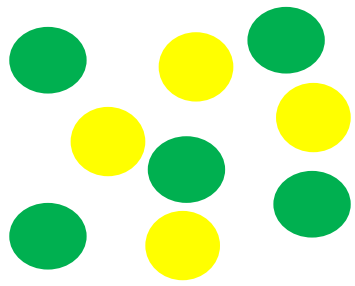	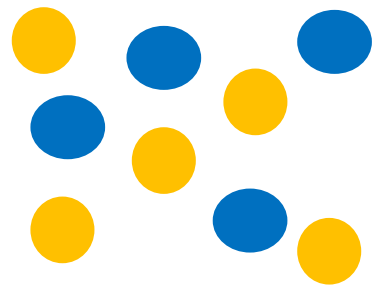	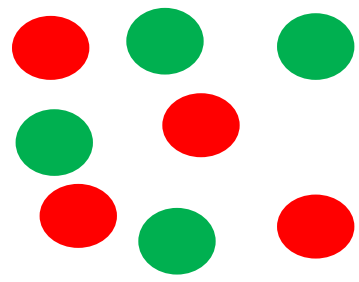
How many red?	How many blue?	How many green?	How many orange?	How many green?

CALCULATING - SUBTRACTION

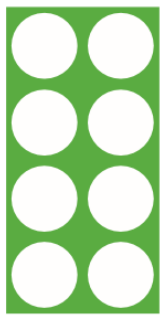 - 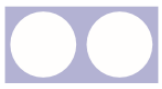 = ☐ 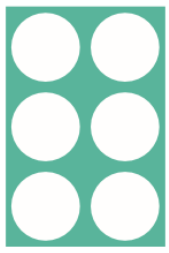 - = ☐

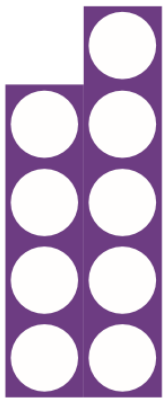 - 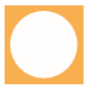 = ☐ 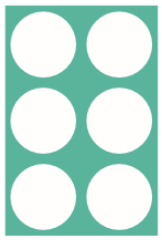 - = ☐

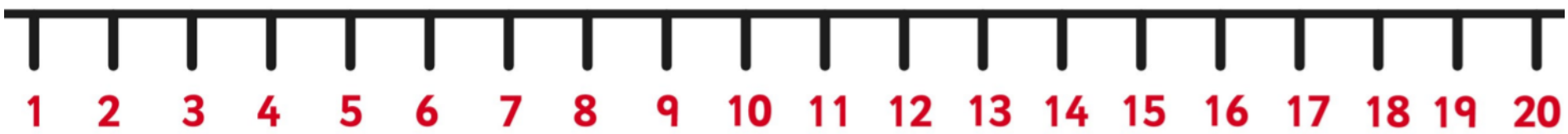

PROPERTIES OF 2D SHAPES

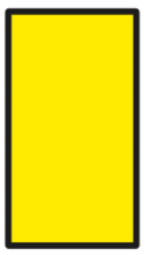

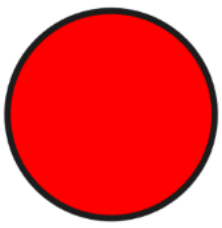

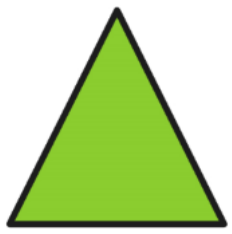

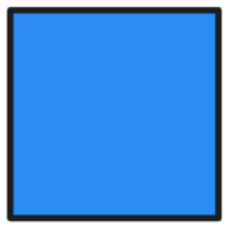

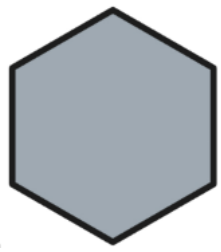

How many sides do each of these 2D shapes have?

☐ ☐ ☐ ☐ ☐