EYFS

DAILY MATHS

03.07.20

COUNTING

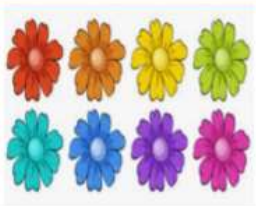	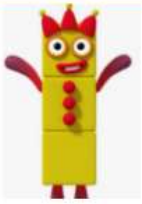	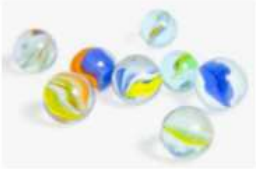	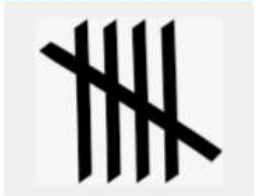	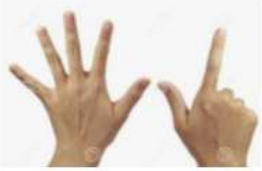
How many?	How many?	How many?	How many?	How many?
8	3	8	5	7

CALCULATING

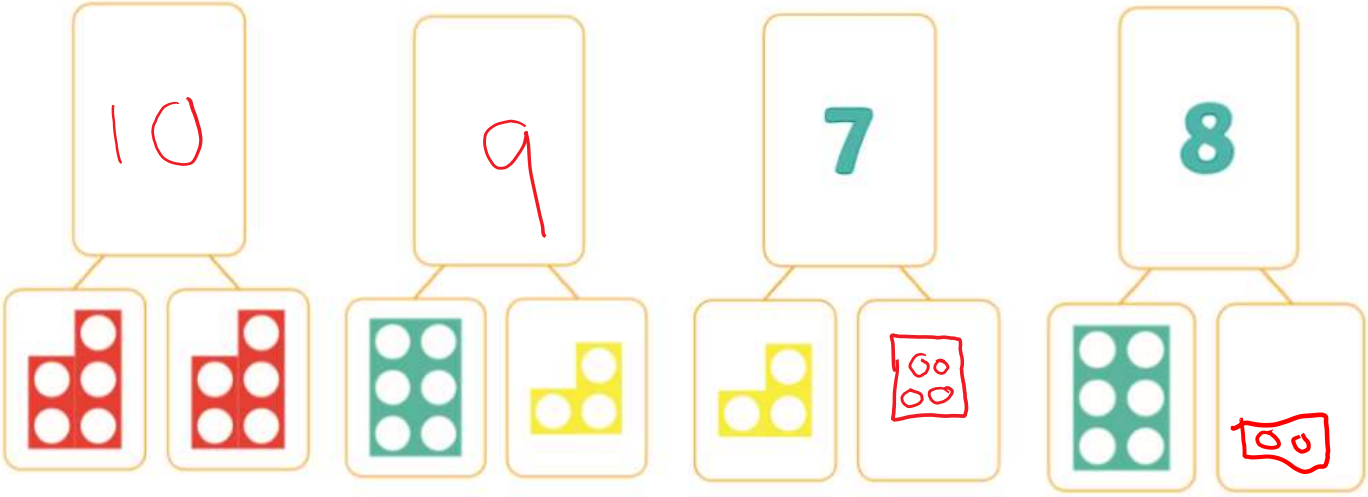

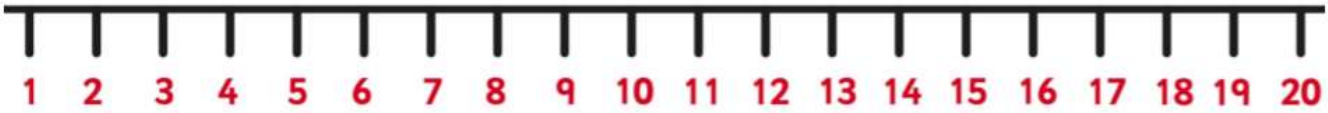

Fill in the missing numbers to complete the number bonds.

PATTERN

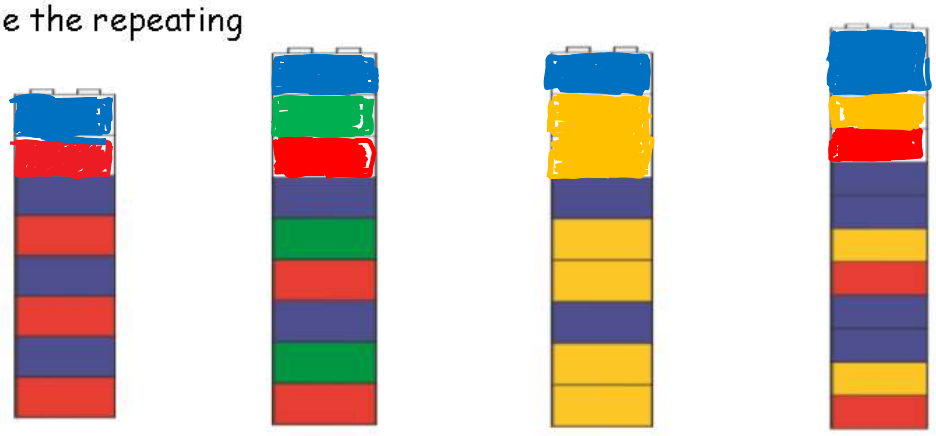

Can you continue the repeating patterns?