EYFS

DAILY MATHS

03.07.20

COUNTING

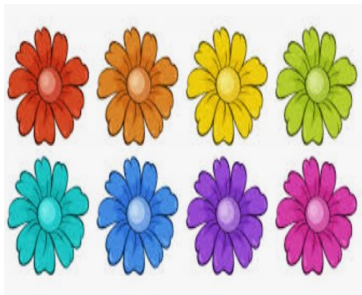	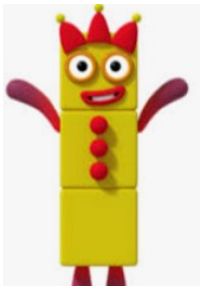	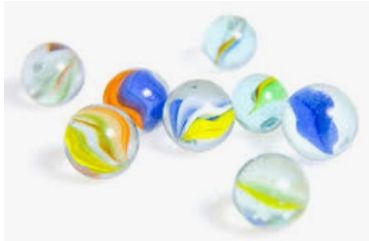	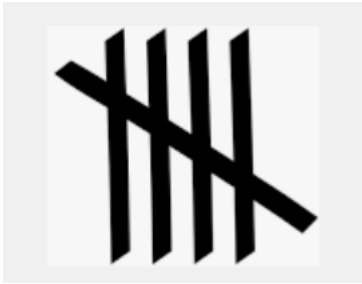	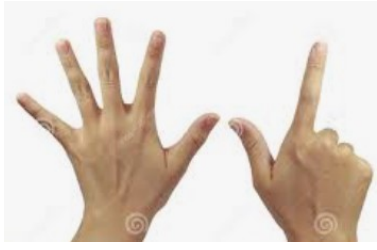
How many?	How many?	How many?	How many?	How many?

CALCULATING

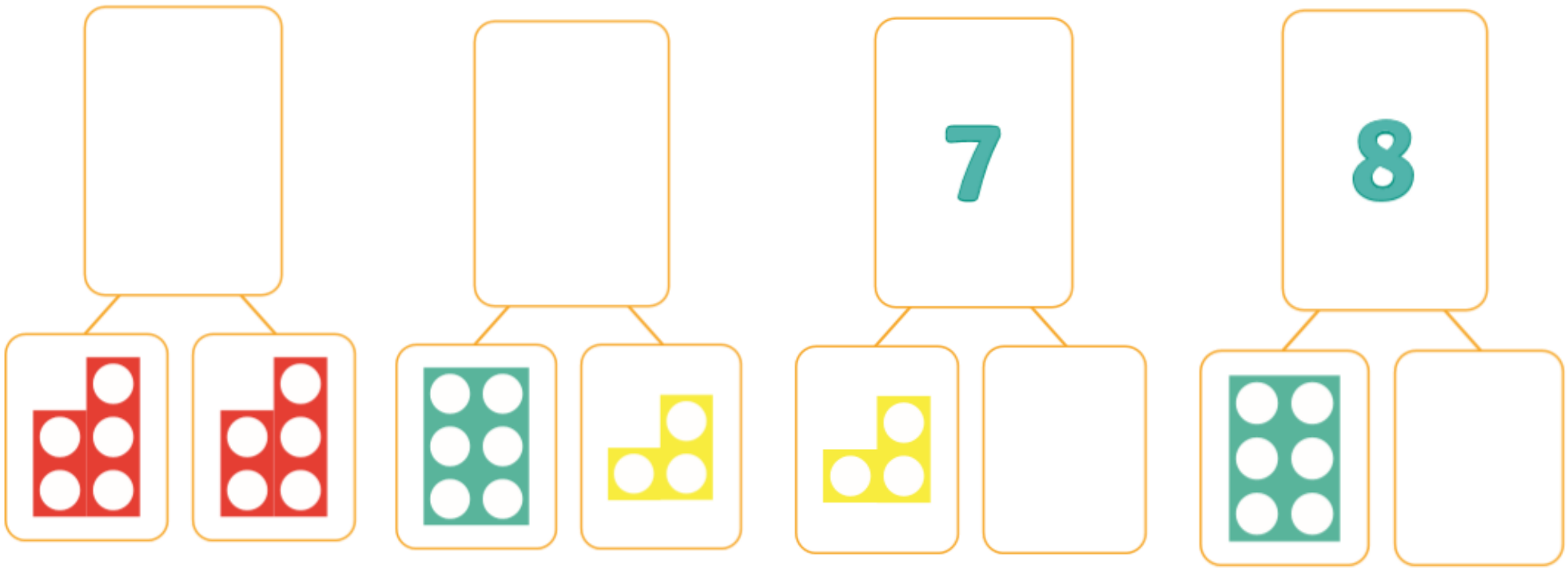

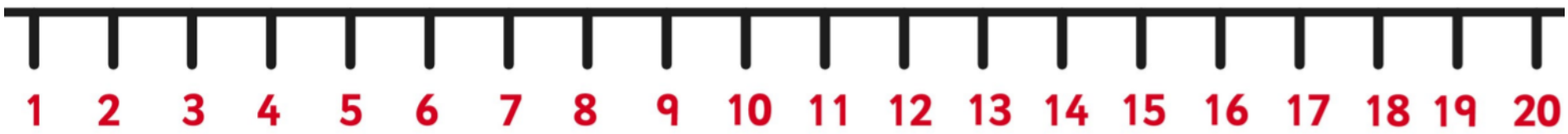

Fill in the missing numbers to complete the number bonds.

PATTERN

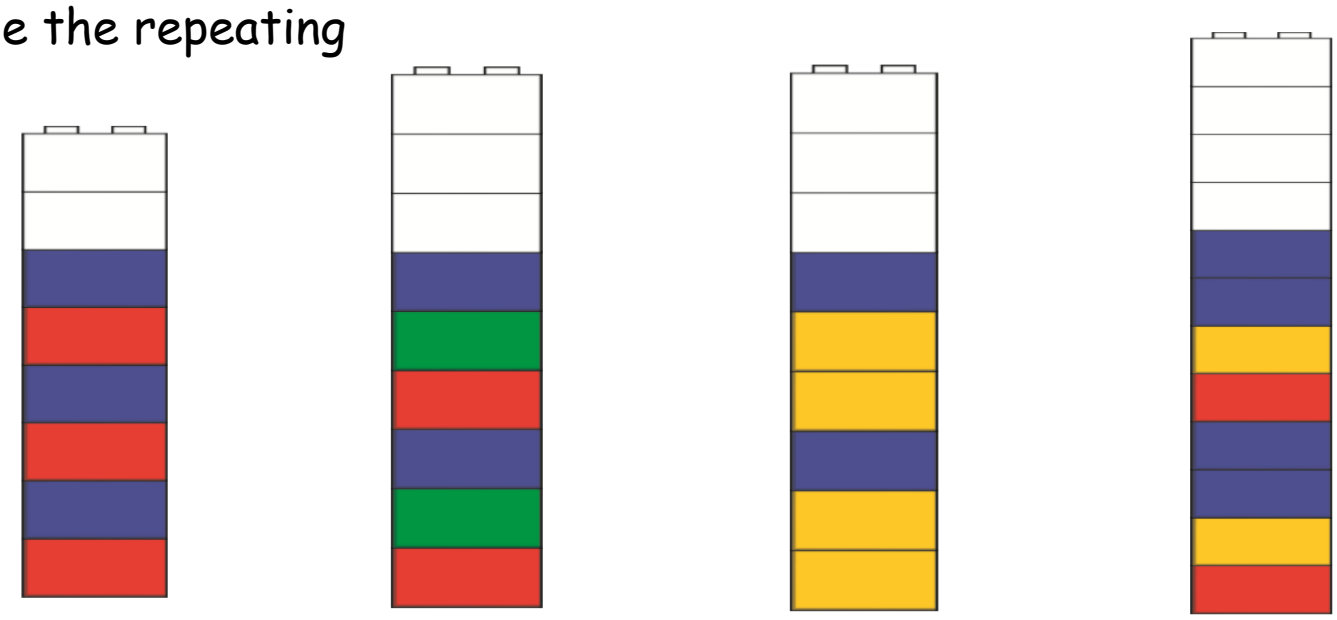

Can you continue the repeating patterns?