EYFS

DAILY MATHS

10/06/2020

COUNTING

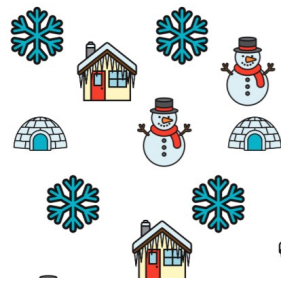	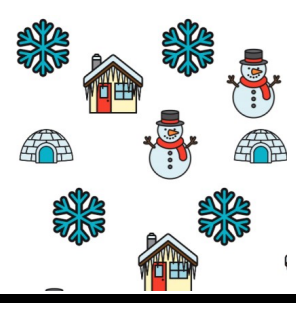	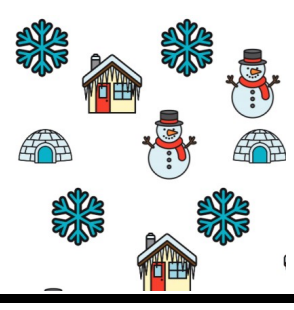	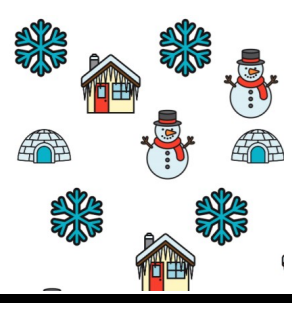	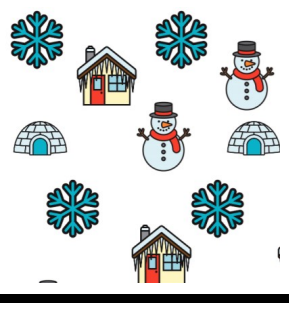
How many snowmen?	How many houses?	How many snowflakes?	How many igloos?	How many altogether?

CALCULATING

Use the tens frame to help you find the answers.

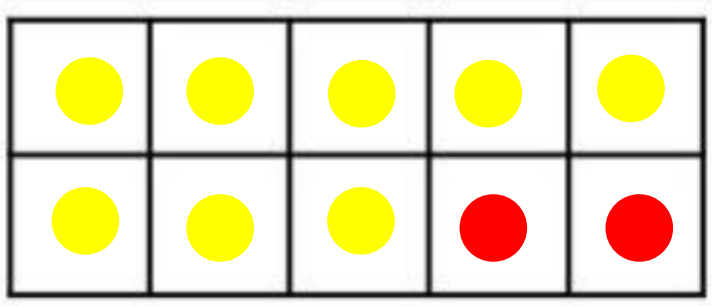

8 + 2 = ☐

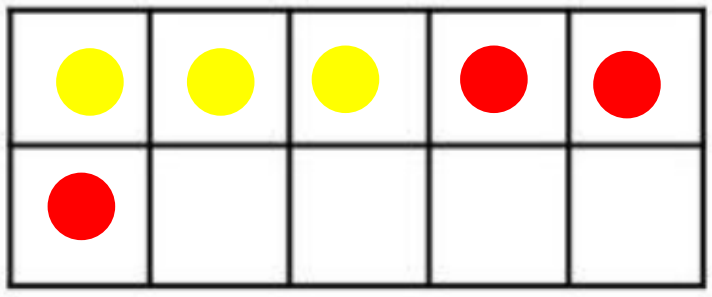

3 + ☐ = 6

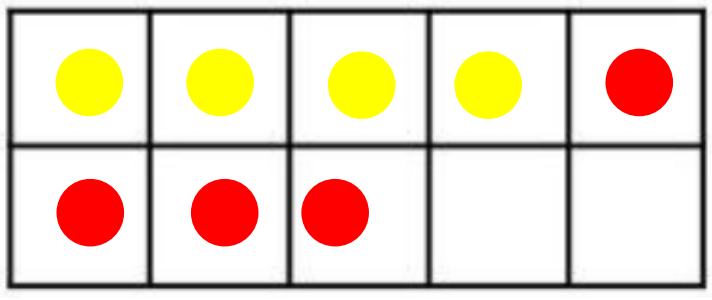

4 + 4 = ☐

NUMBER FORMATION

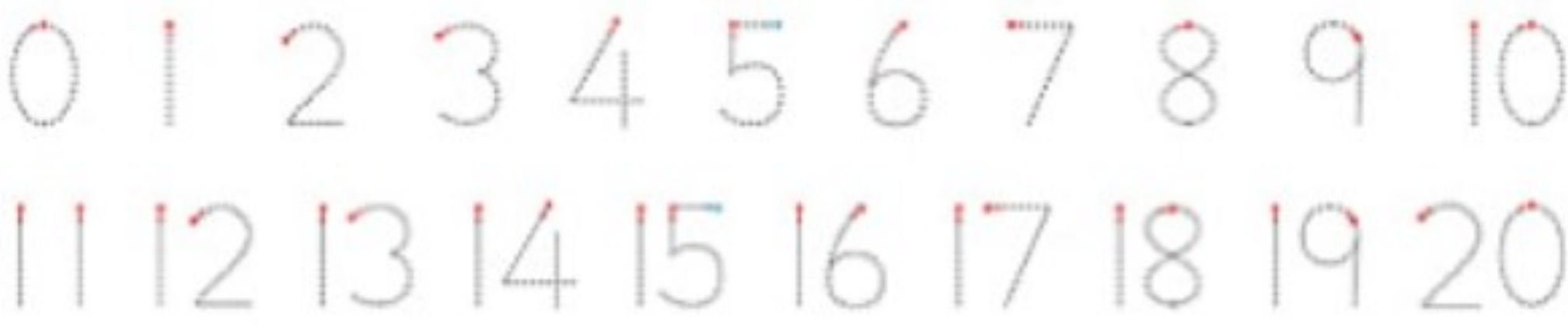

Trace over the numeral, make sure you start in the correct place! Can you recognise and name each numeral as you trace them? Have a go on your own too!