EYFS

DAILY MATHS

11/06/2020

COUNTING

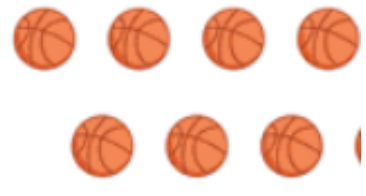	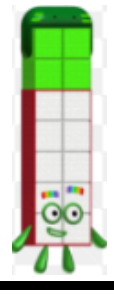	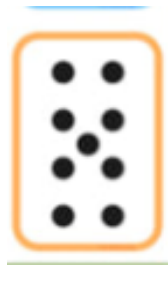	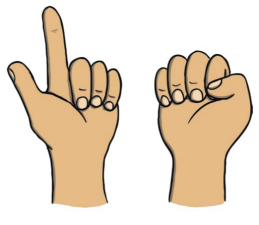	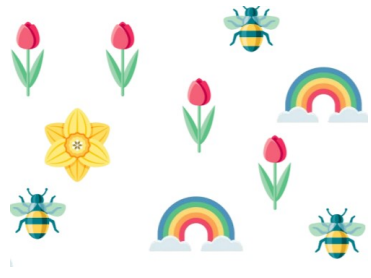
How many?	How many?	How many?	How many?	How many rainbows?

CALCULATING

Use the tens frames to help you find number bonds to 10. Can you think of another way of making 10 in the empty tens frame?

4 + ☐ = ☐

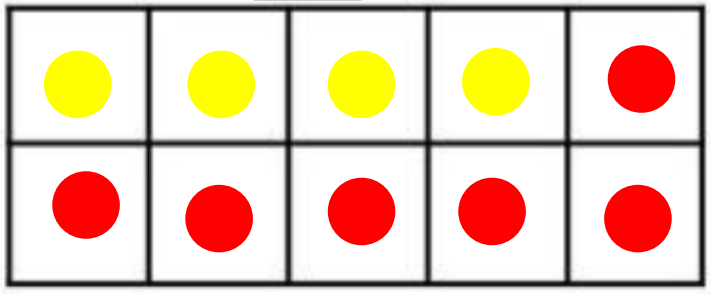

3 + ☐ = ☐

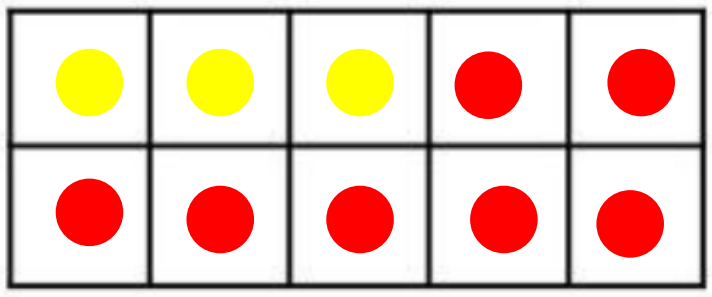

☐ + 2 = ☐

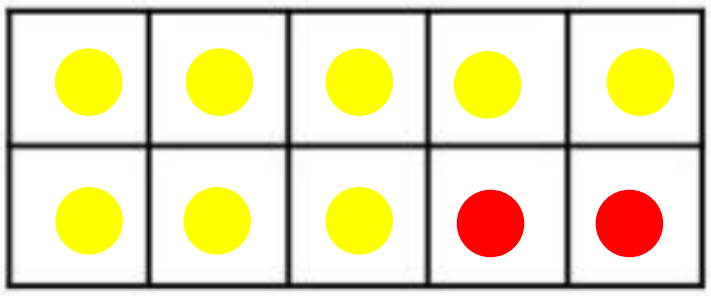

☐ + ☐ = 10

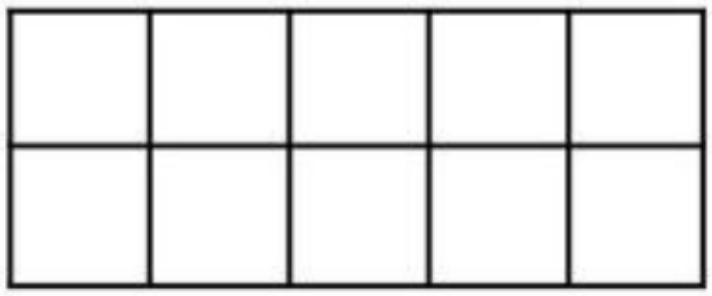

ONE MORE THAN...

Can you find one more than these numbers?

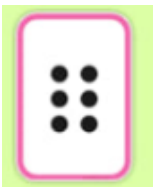

One more than 6 is ☐

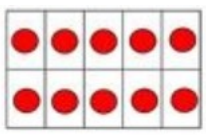

One more than 10 is ☐

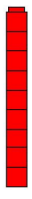

One more than 9 is ☐

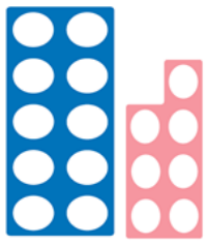

One more than 17 is ☐