EYFS

DAILY MATHS

16.06.20

COUNTING

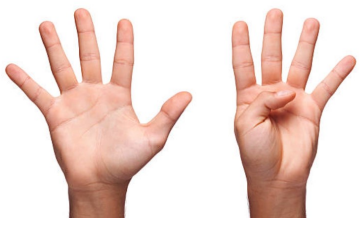	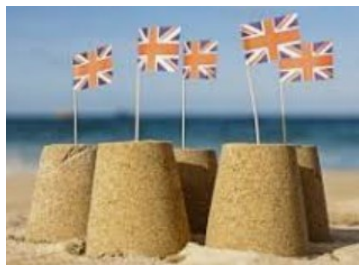	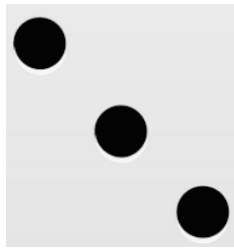	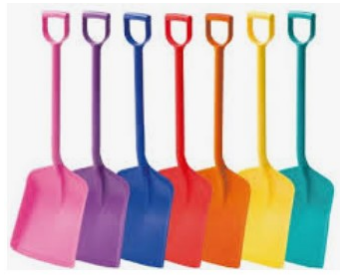	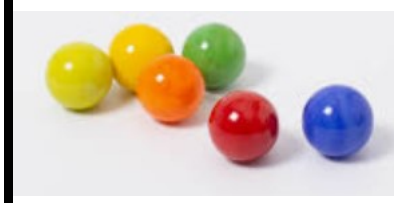
How many?	How many?	How many?	How many?	How many?

CALCULATING

Number bonds to 10 in ten-frames. Fill in the missing answers.

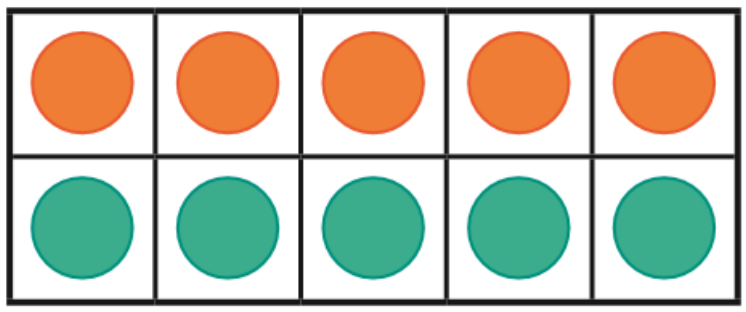

5 + ☐ = 10

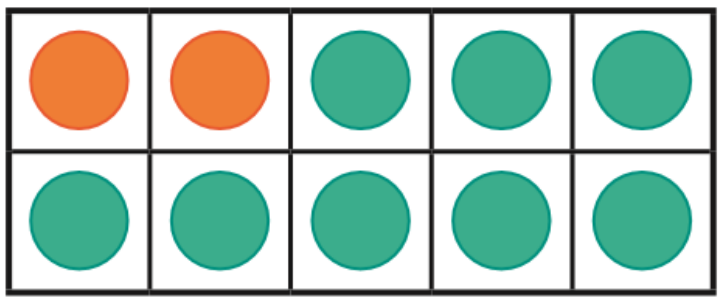

☐ + ☐ = ☐

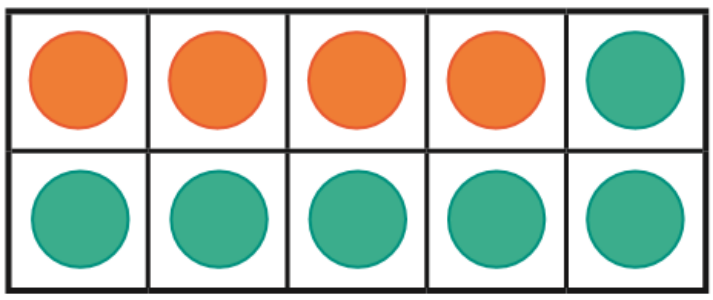

☐ + ☐ = 10

Can you create your own?

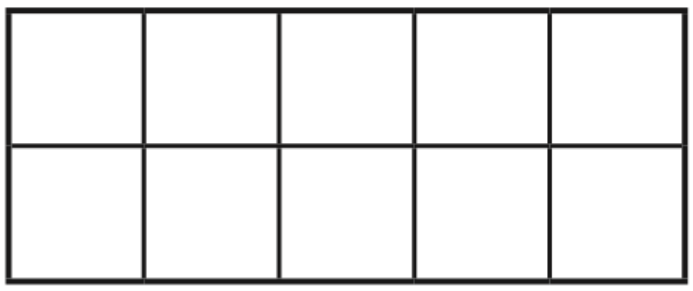

☐ + ☐ = ☐

COMPARING QUANTITIES

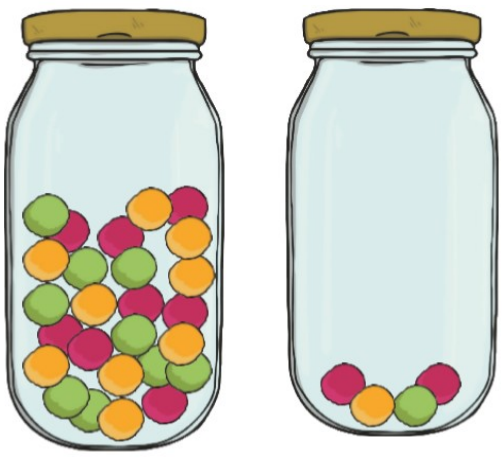

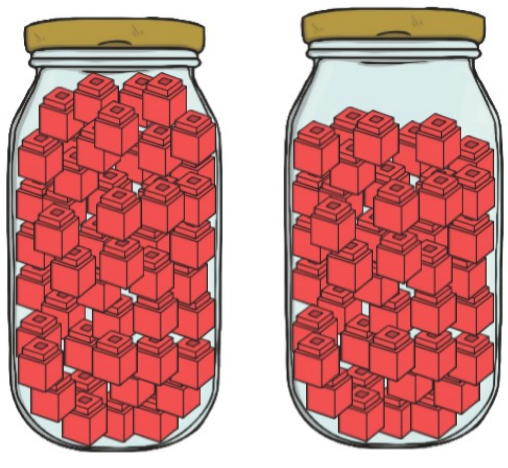

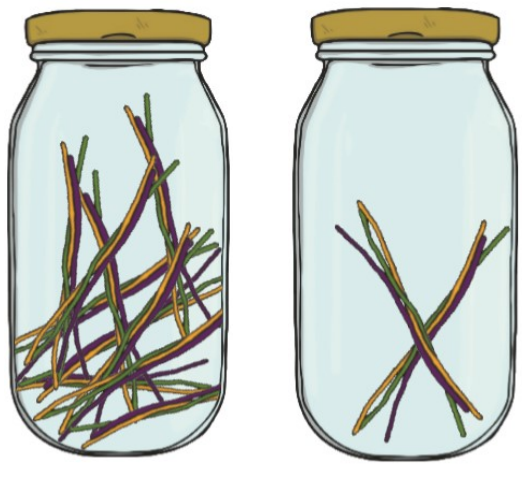

Which has more and which has fewer?