EYFS

DAILY MATHS

19.06.20

COUNTING

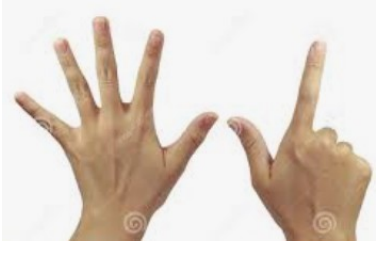	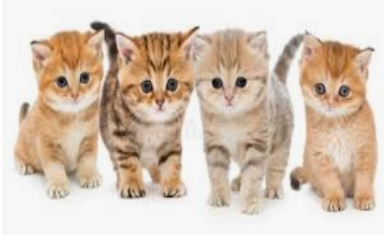	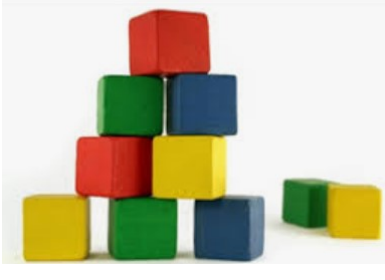	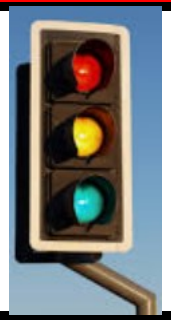	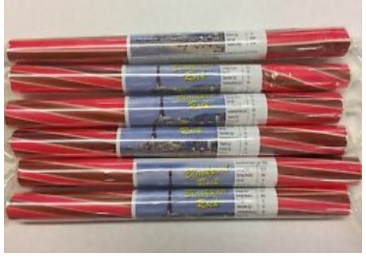
How many?	How many?	How many?	How many?	How many?

CALCULATING

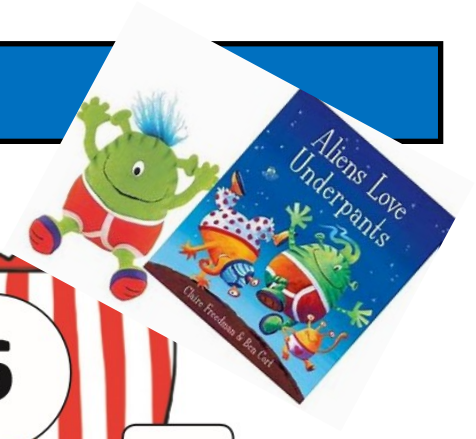

Fill in the missing numbers to complete the number bonds.

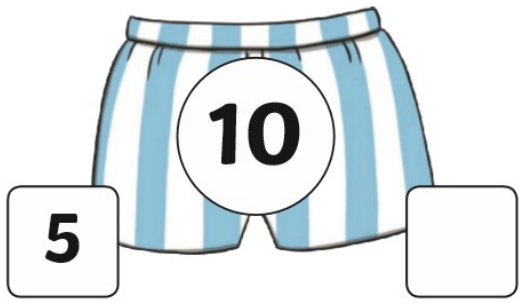

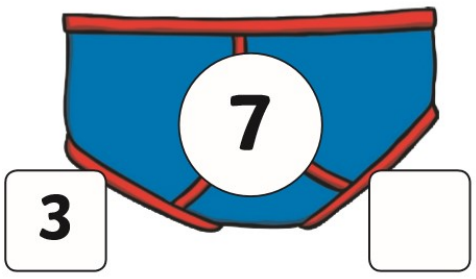

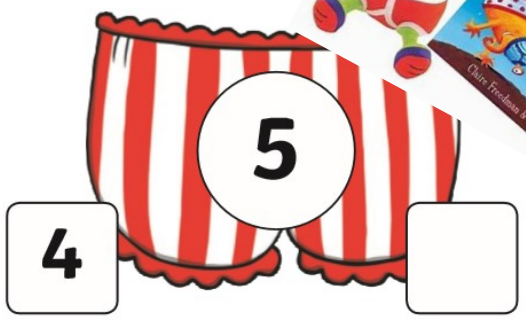

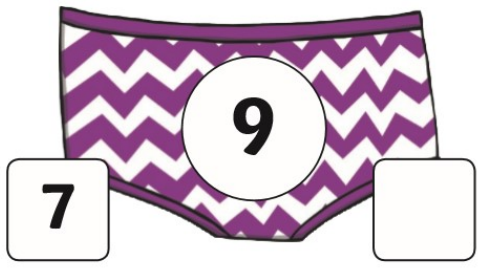

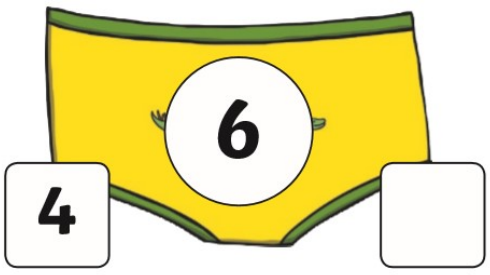

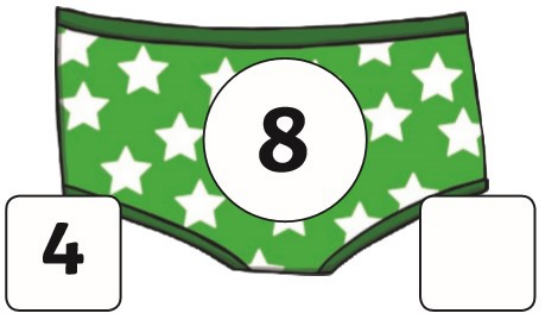

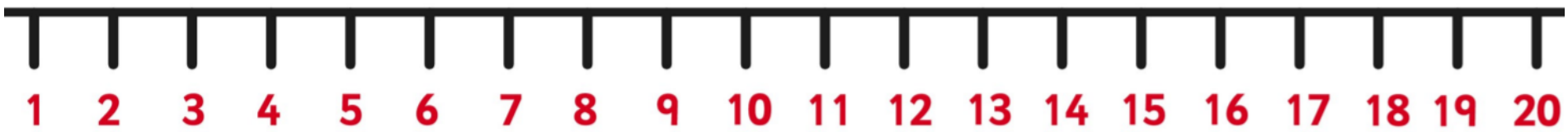

MAKING HALF

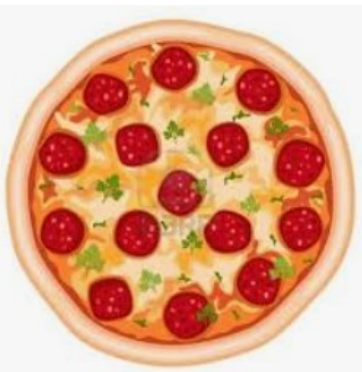

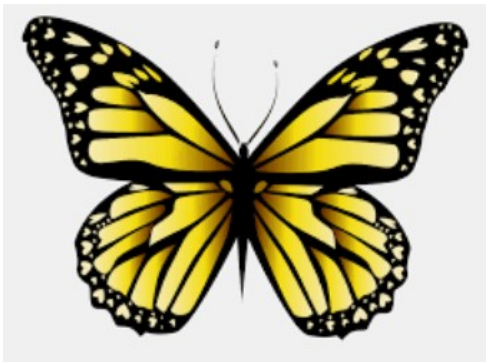

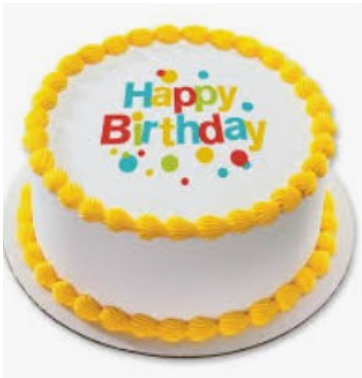

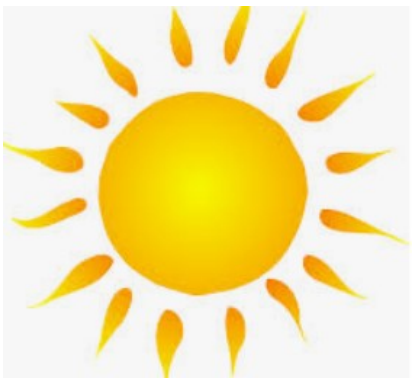

Draw a line through the objects to make them into two halves.