EYFS

DAILY MATHS

22/06/2020

COUNTING

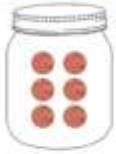	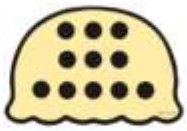	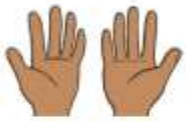	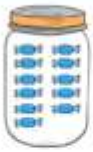	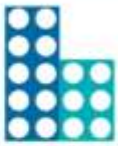
How much?	How many?	How many?	How many?	How many?
6	11	10	10	16

CALCULATING

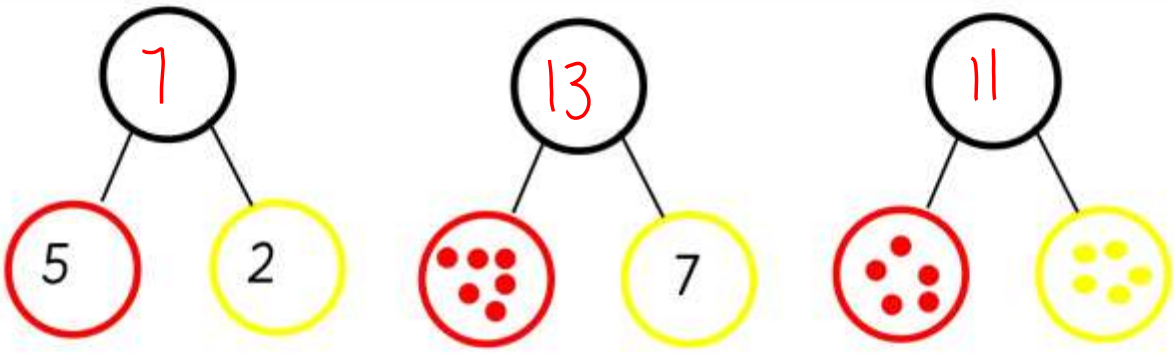

10 - 3 = 7

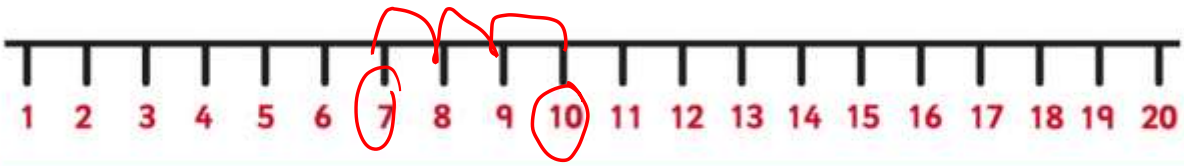

LENGTH

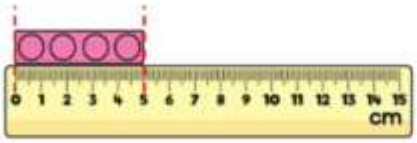

How long are the cubes?

5cm

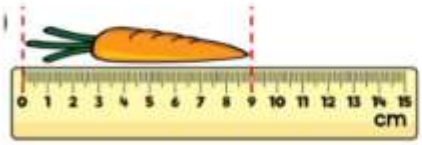

How long is the carrot?

9cm

Which one is the longest? How do you know?

The carrot because it is 11cm longer.