EYFS

DAILY MATHS

24/06/2020

COUNTING

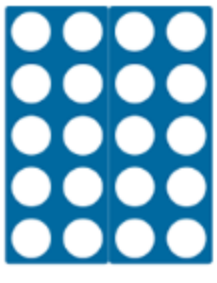	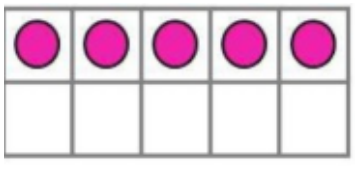	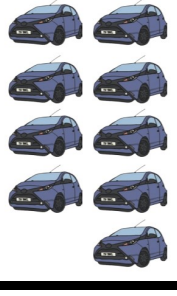	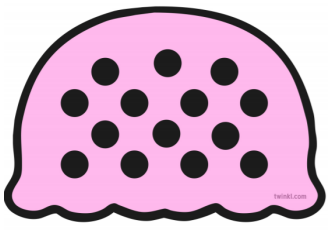	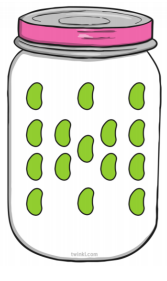
How many?	How many?	How many?	How many?	How many?

CALCULATING

Use the tens frame to help you find the answers.

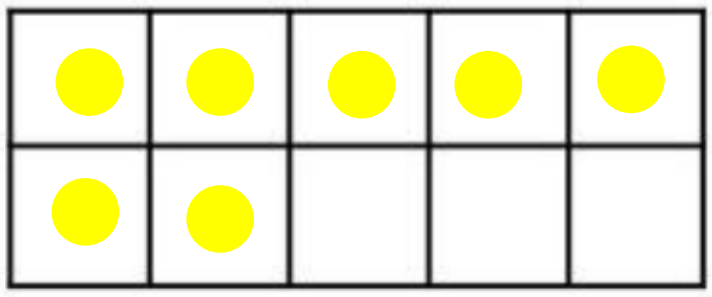

7 + 0 = ☐

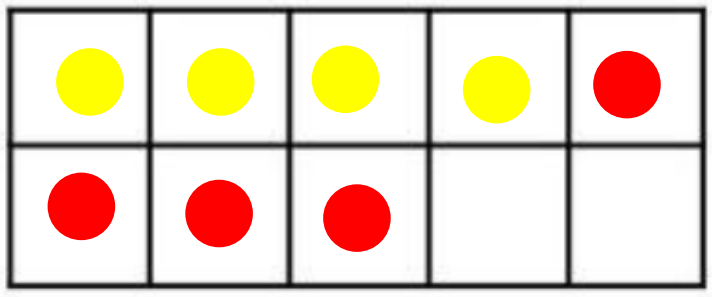

4 + ☐ = 8

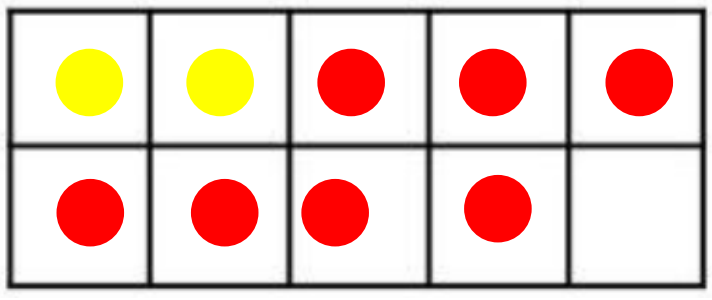

2 + 7 = ☐

ESTIMATION

Explain that this is an estimation game. Show each jar to you child for a few seconds encouraging them to make an estimation in the first box and then an actual count in the second box.

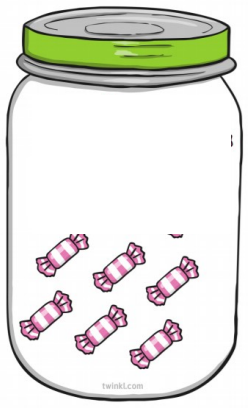

Estimation ☐ Actual ☐

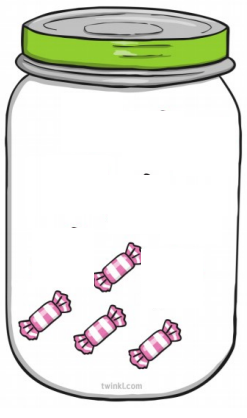

Estimation ☐ Actual ☐