EYFS

DAILY MATHS

26/06/2020

COUNTING

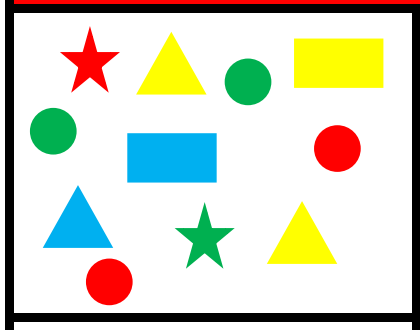	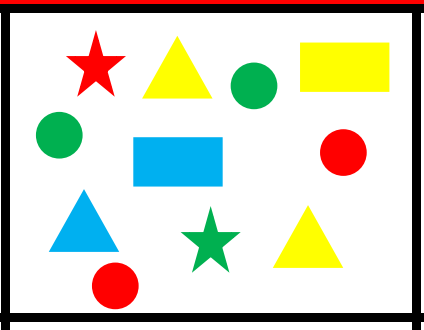	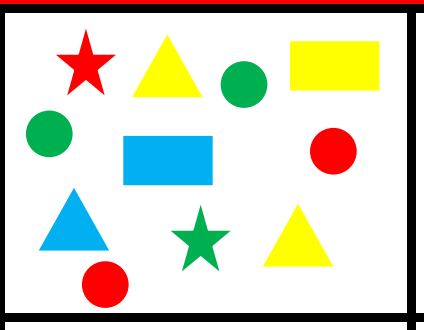	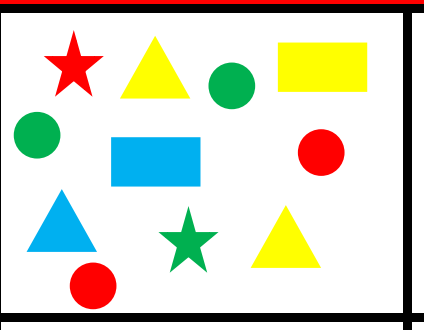	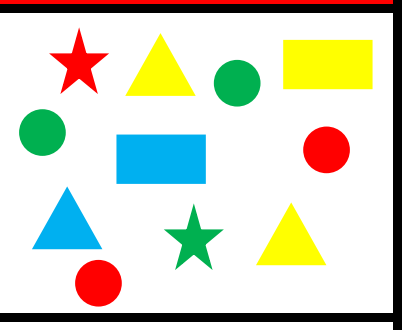
How many triangles?	How many stars?	How many circles?	How many rectangles?	How many are red and green?

CALCULATING

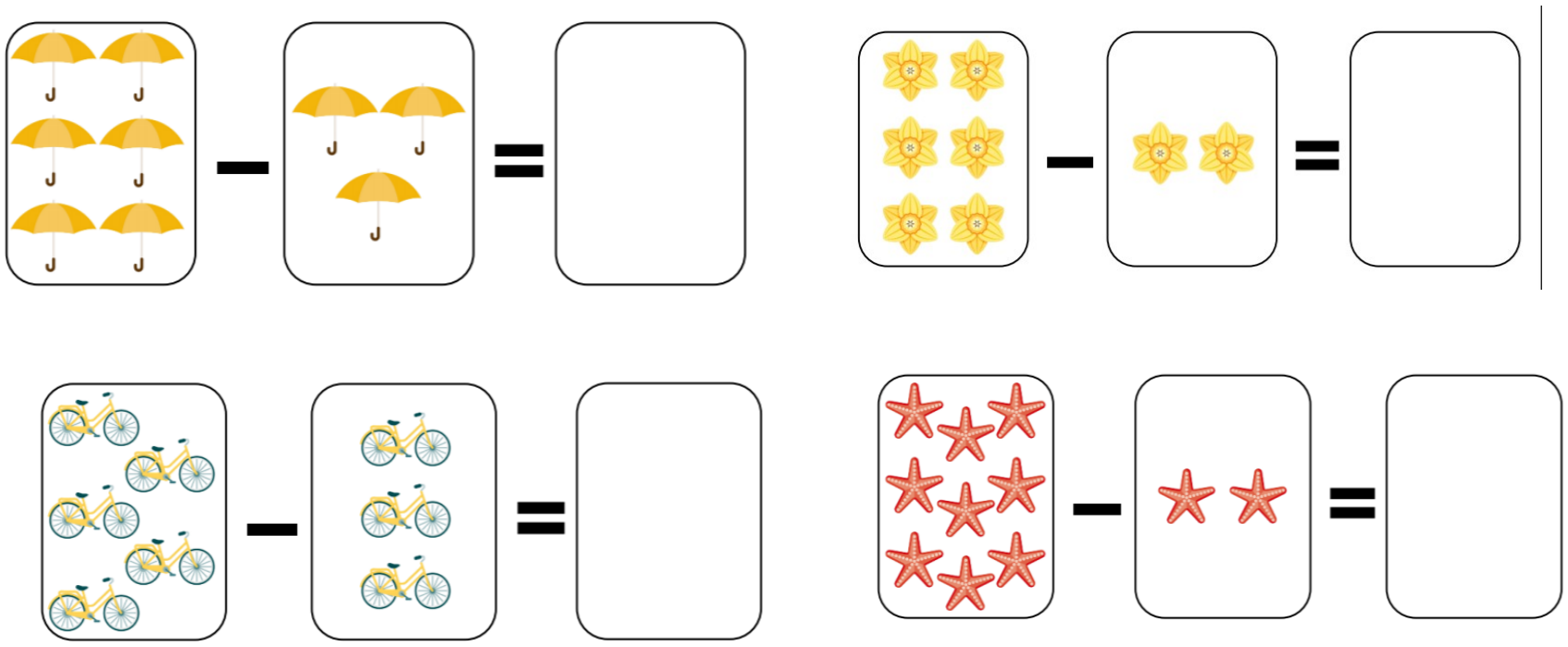

Can you find the total amount? Please encourage your child to count backwards from the first amount to find the total. (E.g. count back from 6 for the first example to find the answer, '6' 5, 4, 3)

MISSING NUMBERS

Fill in the missing numbers

5	6		8	

10		8		6

	14	15		17

20	19			