EYFS

DAILY MATHS

08/07/2020

COUNTING

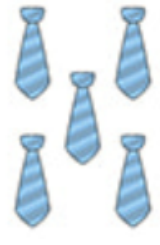	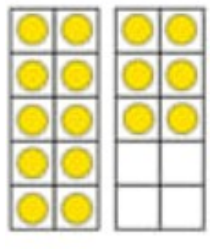	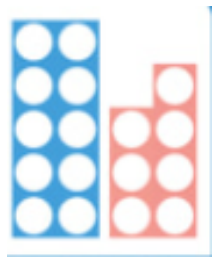	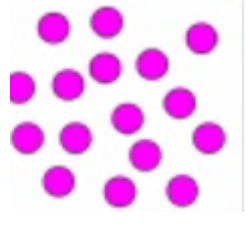	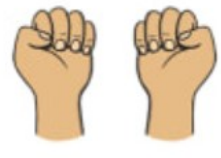
How many?	How many?	How many?	How many?	How many?

CALCULATING

Use the tens frame to help you find the answers.

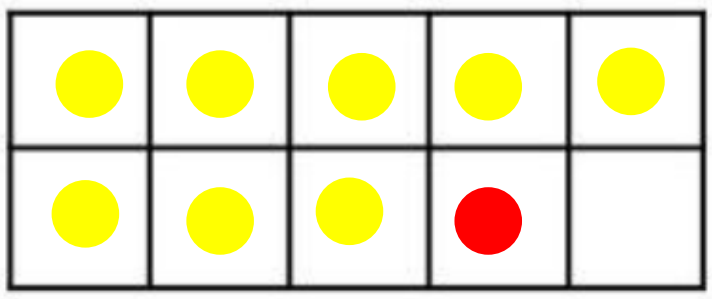

8 + 1 = ☐

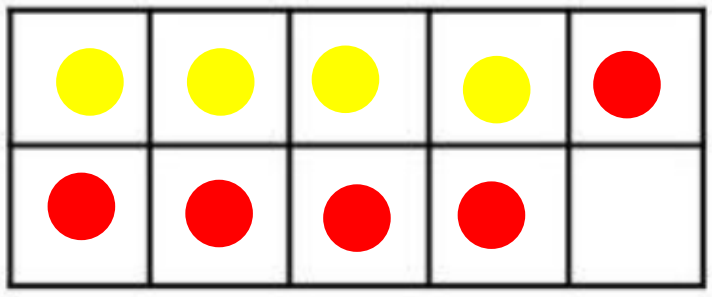

4 + ☐ = 9

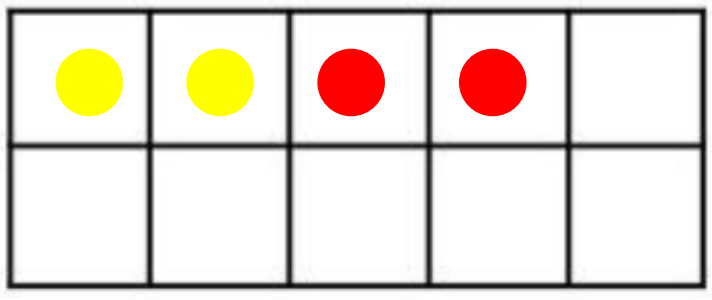

2 + 2 = ☐

ESTIMATION

Explain that this is an estimation game. Show each jar to your child for a few seconds encouraging them to make an estimation in the first box and then an actual count in the second box.

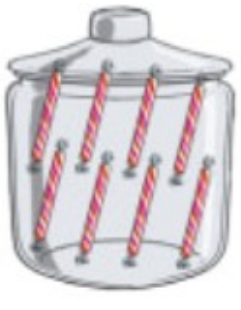

Estimation ☐ Actual ☐

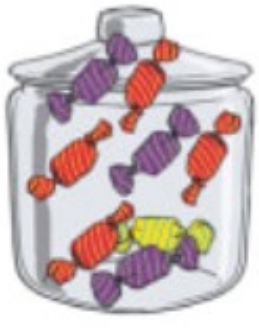

Estimation ☐ Actual ☐