EYFS

DAILY MATHS

13.07.20

COUNTING

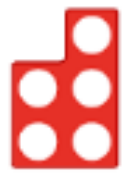	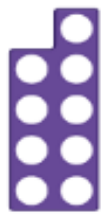	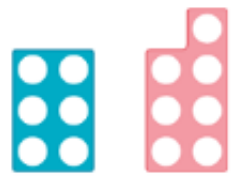	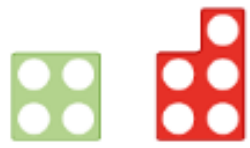	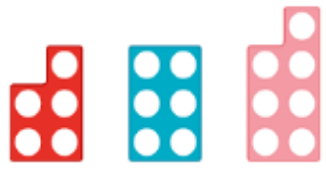
How many?	How many?	How many?	How many?	How many?

CALCULATING - SUBTRACTION

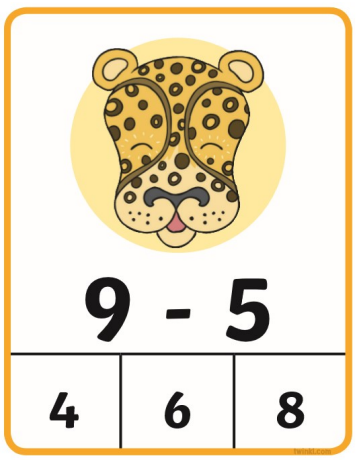

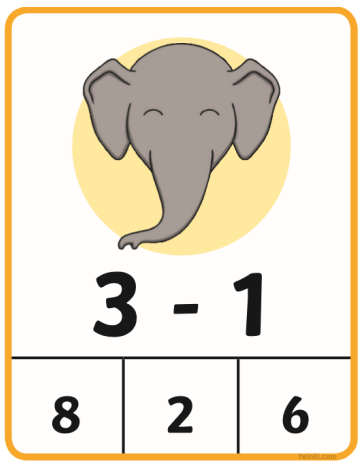

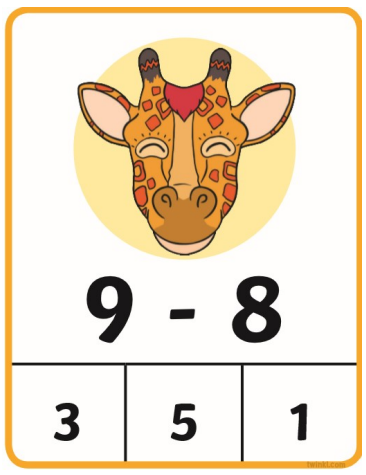

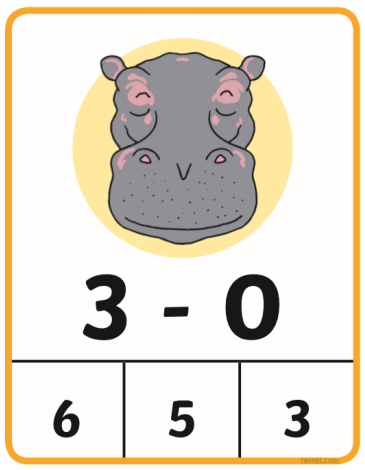

Circle the correct answer.

10 - 9 =	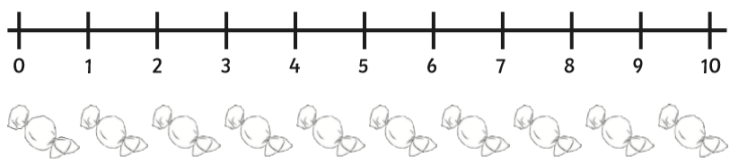	8 - 5 =	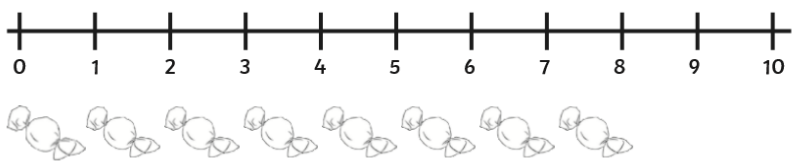
8 - 6 =	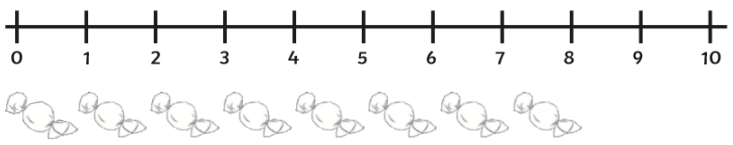	10 - 5 =	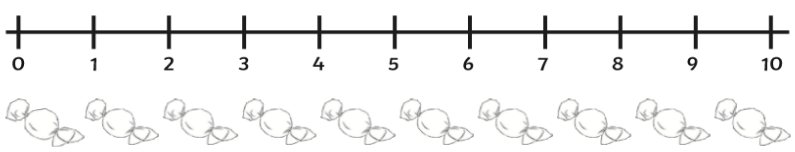

FINDING HALF - A SLICE OF PIE

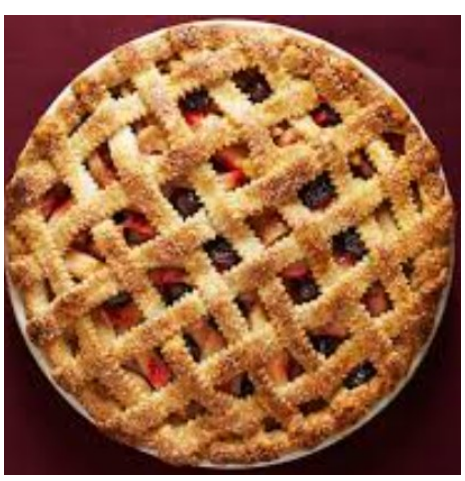

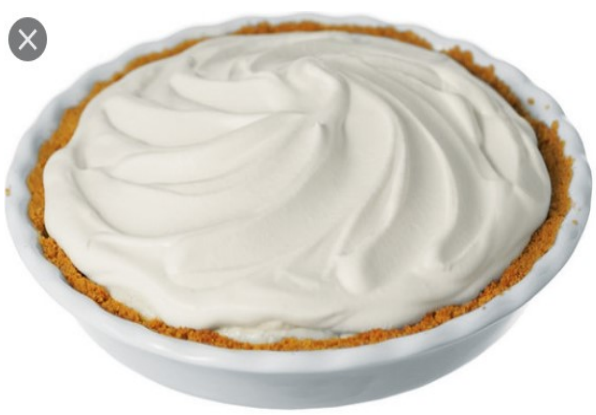

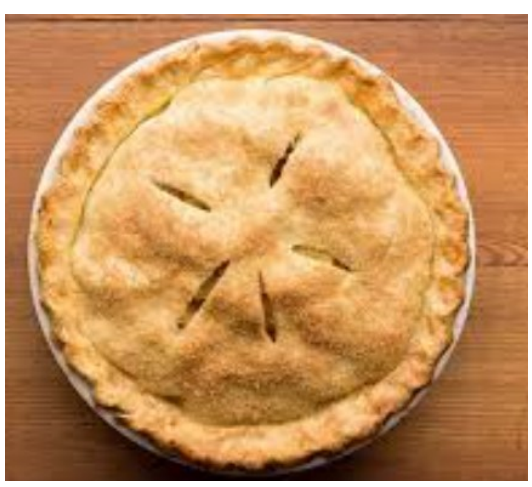

Can you draw a line through these pies to make them into two halves?