EYFS

DAILY MATHS

14.07.20

COUNTING

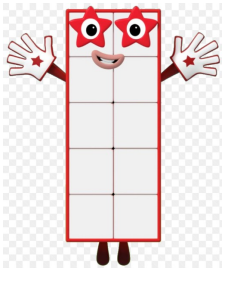	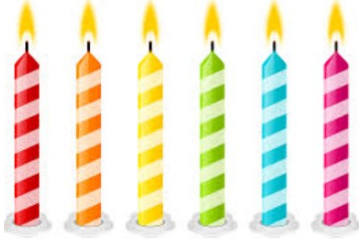	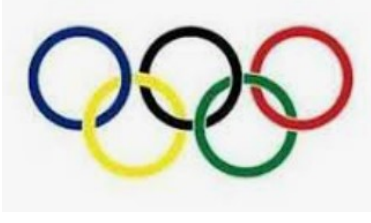	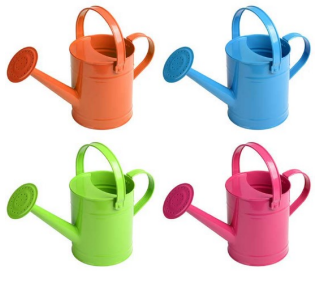	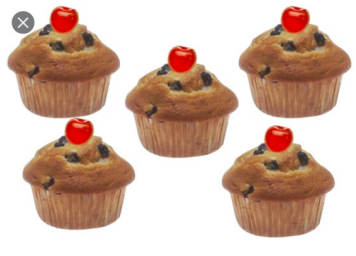
How many?	How many?	How many?	How many?	How many?

CALCULATING

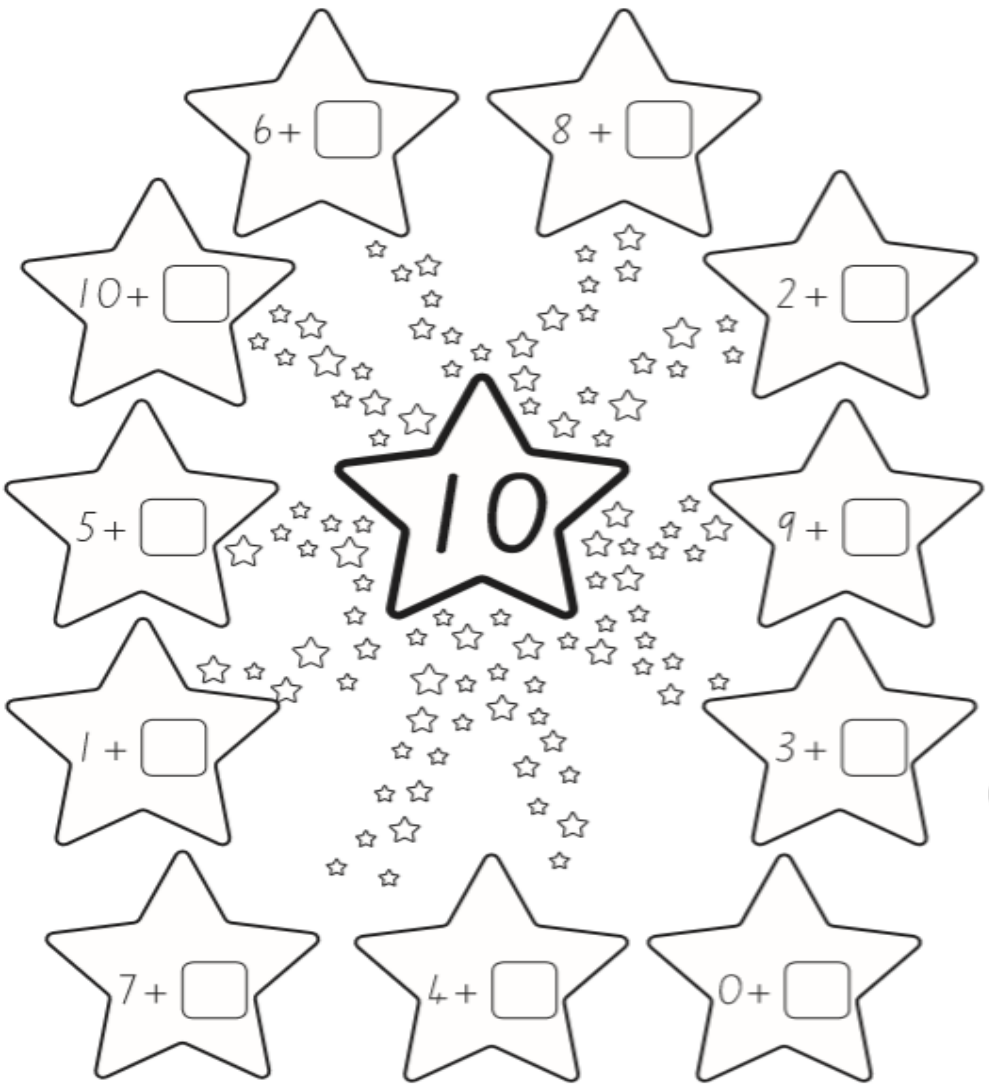

Star number bonds to 10.

Write the missing number to make each star equal to 10.

PATTERN

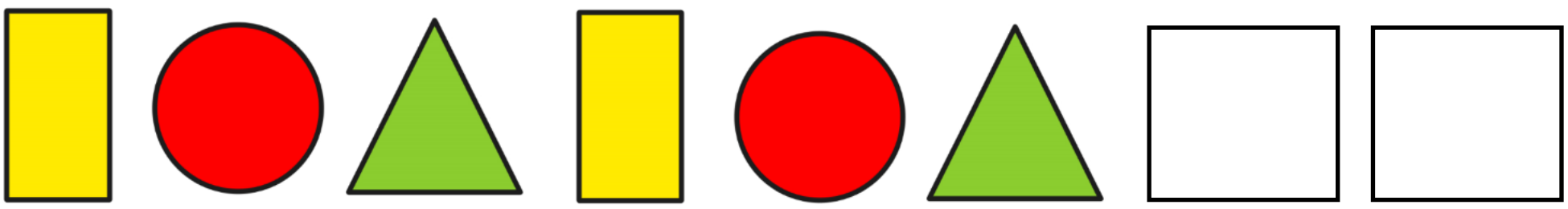

Can you continue the repeating pattern?