EYFS

DAILY MATHS

15.07.20

COUNTING

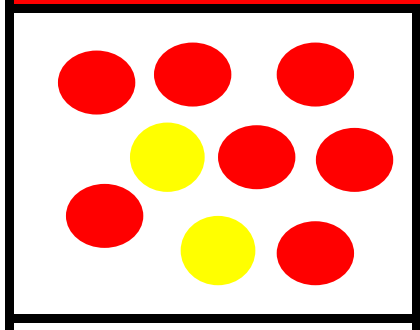	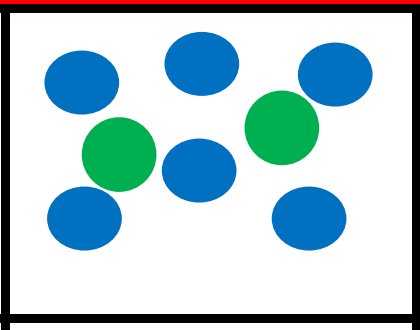	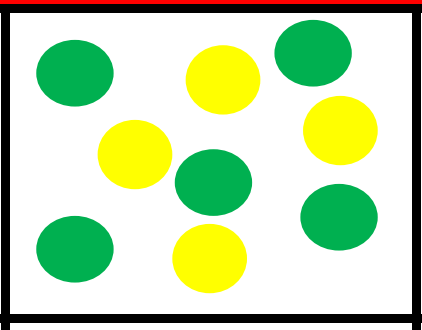	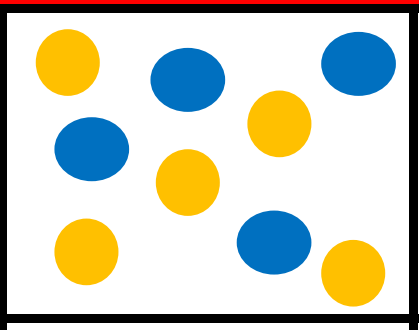	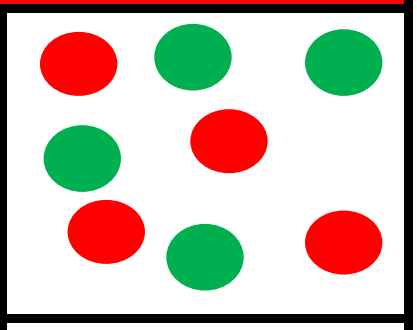
How many yellow?	How many blue?	How many green?	How many orange?	How many red?

CALCULATING - DOUBLING

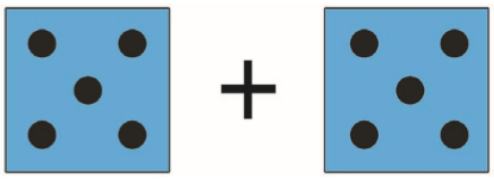

5+5=_____

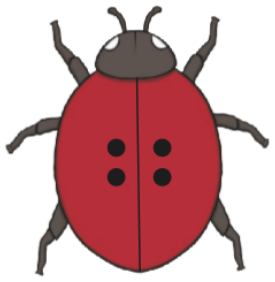

2+2=_____

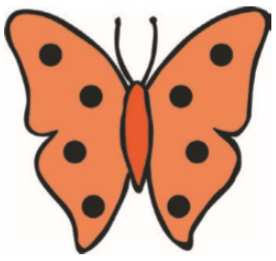

4+4=_____

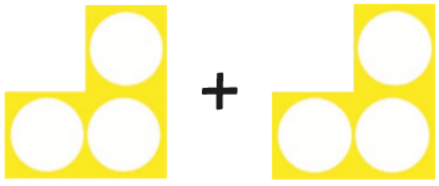

3+3=_____

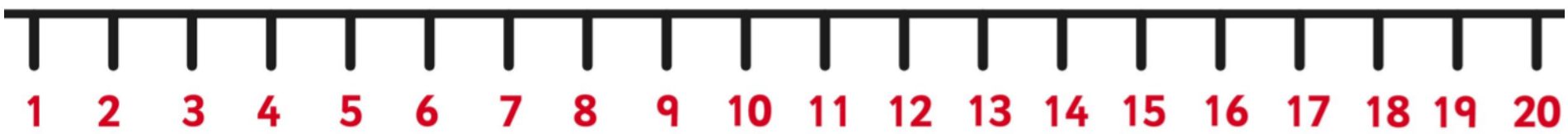

SHAPE, SPACE AND MEASURE - LENGTH

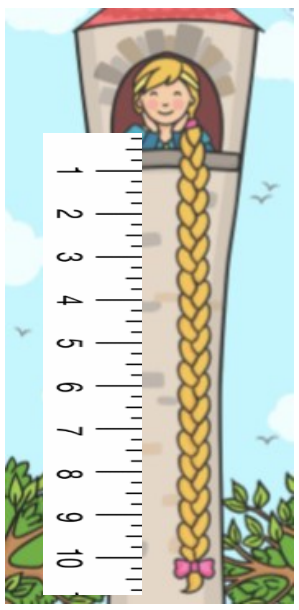

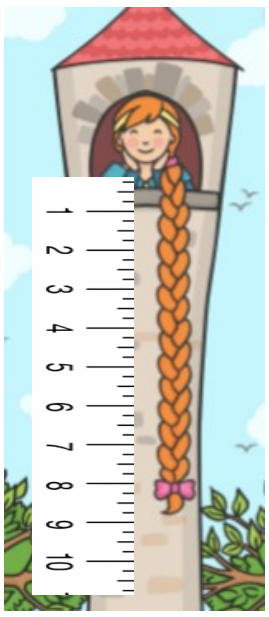

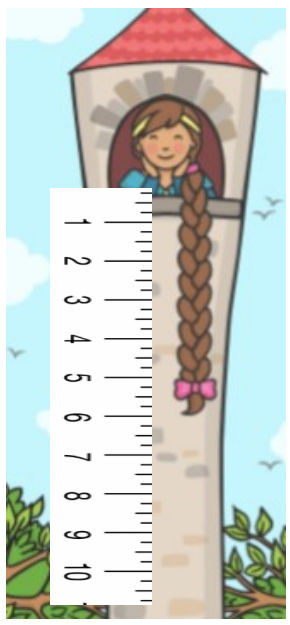

Measure the length of Rapunzel's hair in cm.