EYFS

DAILY MATHS

06/07/2020

COUNTING

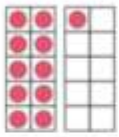	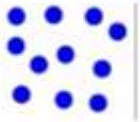	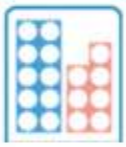	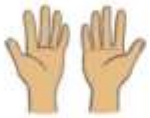	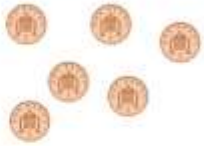
How much? 11	How many? 11	How many? 17	How many? 10	How many? 6p

CALCULATING

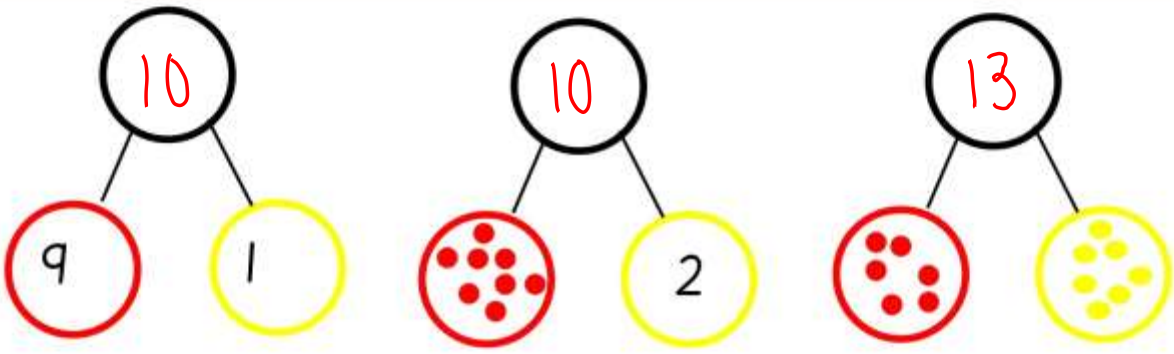

7 - 1 = 6

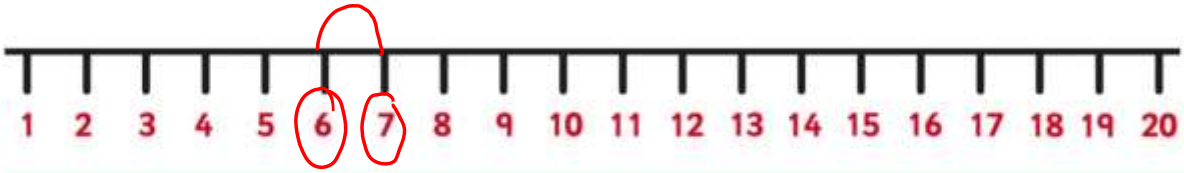

LENGTH

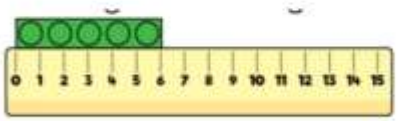

How long are the cubes?

6

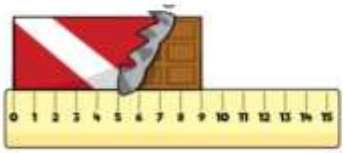

How long is the chocolate?

9

Which one is the longest? How did you know?

Chocolate because it has the longest length