EYFS

DAILY MATHS

14.07.20

COUNTING

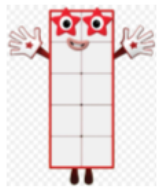	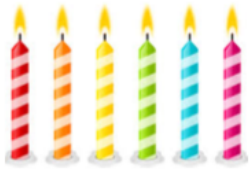	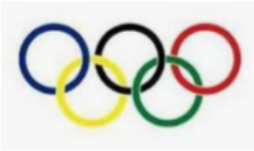	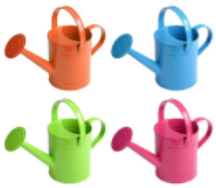	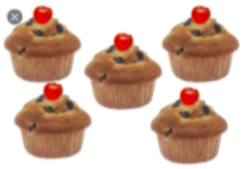
How many? 10	How many? 6	How many? 5	How many? 4	How many? 5

CALCULATING

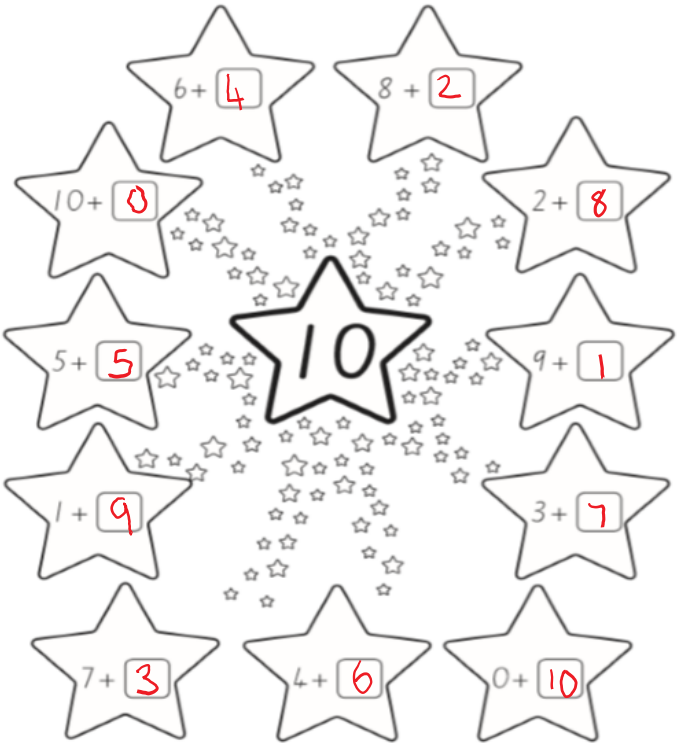

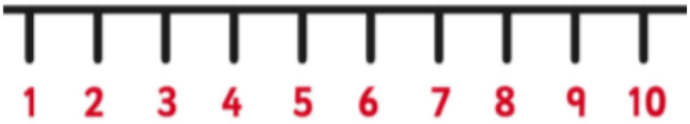

Star number bonds to 10.

Write the missing number to make each star equal to 10.

PATTERN

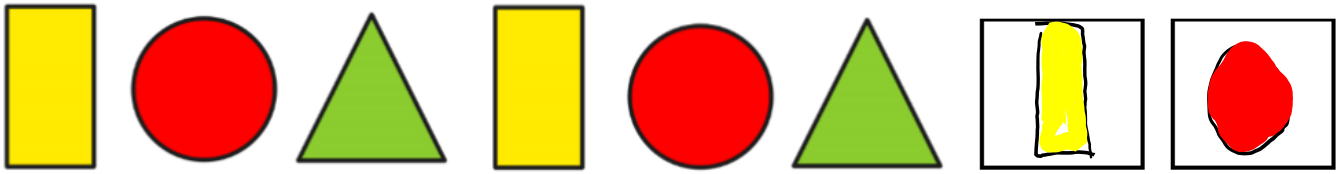

Can you continue the repeating pattern?