EYFS

DAILY MATHS

17.07.20

COUNTING

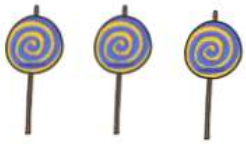	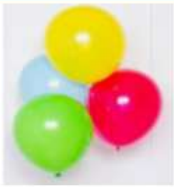	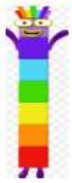	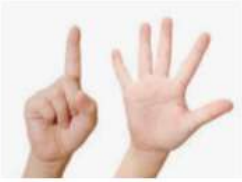	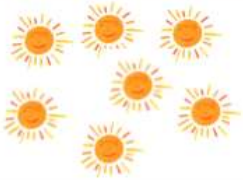
How many?	How many?	How many?	How many?	How many?
3	4	7	6	7

CALCULATING

Fill in the missing numbers to complete the number sentences.

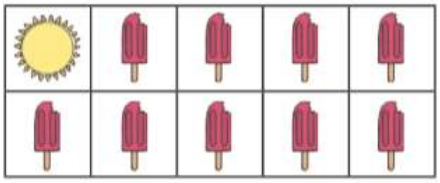

1 + 9 = 10

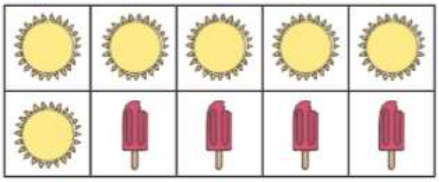

6 + 4 = 10

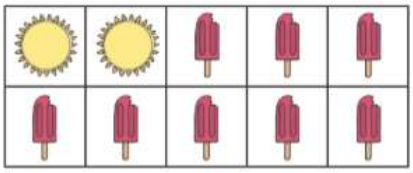

2 + 8 = 10

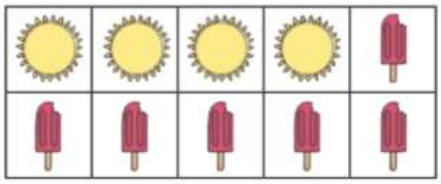

4 + 6 = 10

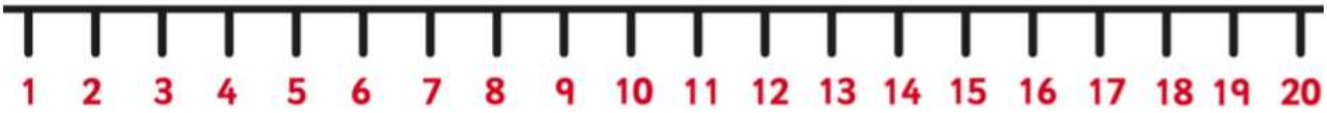

2D SHAPE

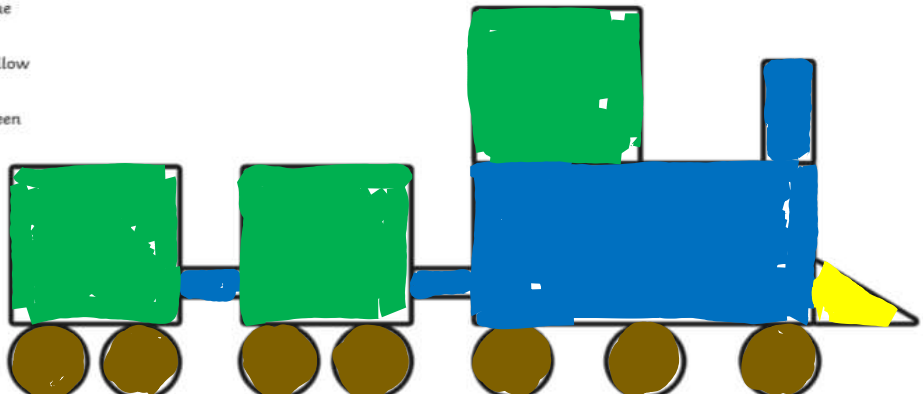

○ = brown

▭ = blue

△ = yellow

□ = green